Name: _____ Date: _____

Manipulatives

Draw a dot card that is the same as the dot cards put together.

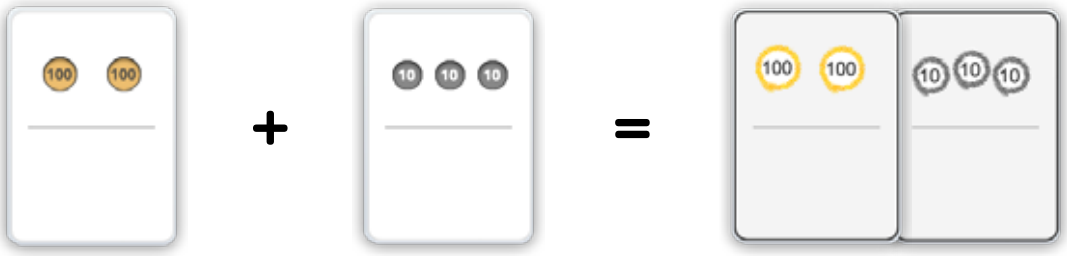

Example

ANSWER KEY

1

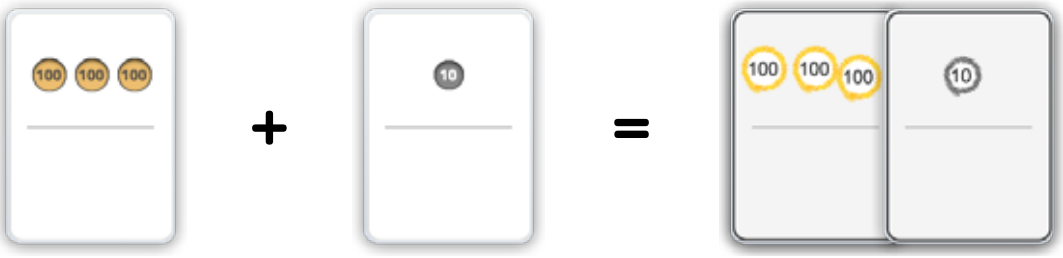

2

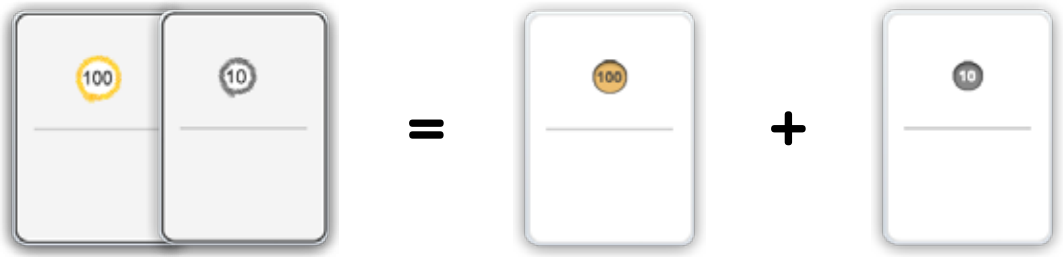

Copyright © 2014 Symphony Learning LLC. Permission is granted to reproduce this sheet for classroom use.

Name: _____ Date: _____

Manipulatives

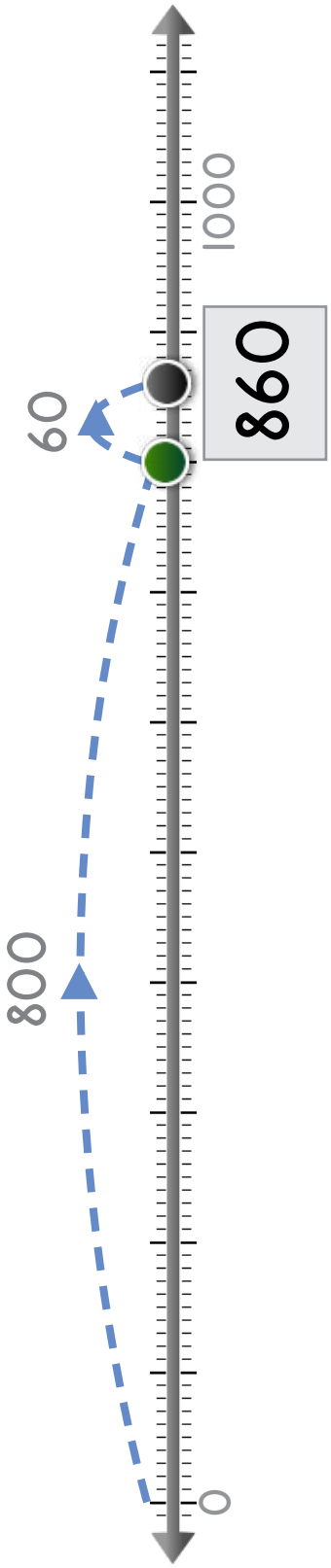

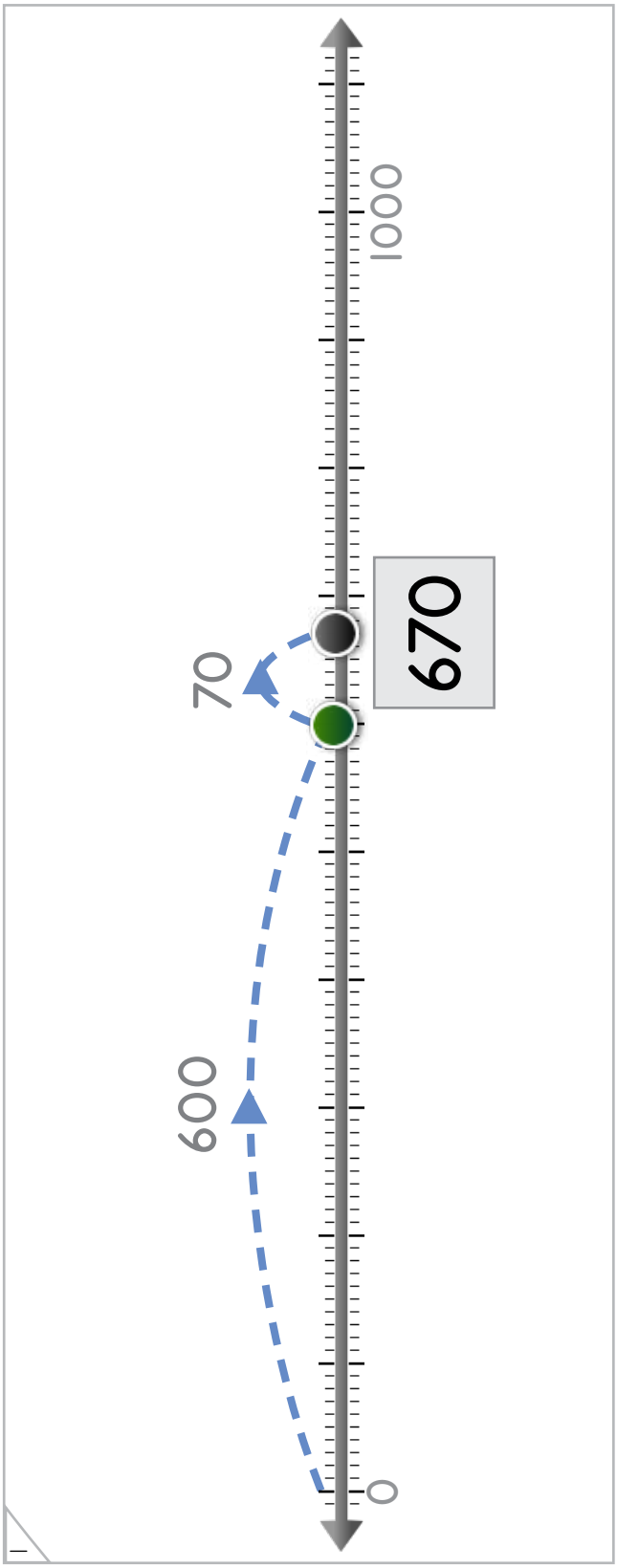

The dot jumps two times. Write the number where the dot lands.

Example

ANSWER KEY

Copyright © 2014 Symphony Learning LLC. Permission is granted to reproduce this sheet for classroom use.

Name: _____ Date: _____

Manipulatives

The dot jumps two times. Write the number where the dot lands.

1

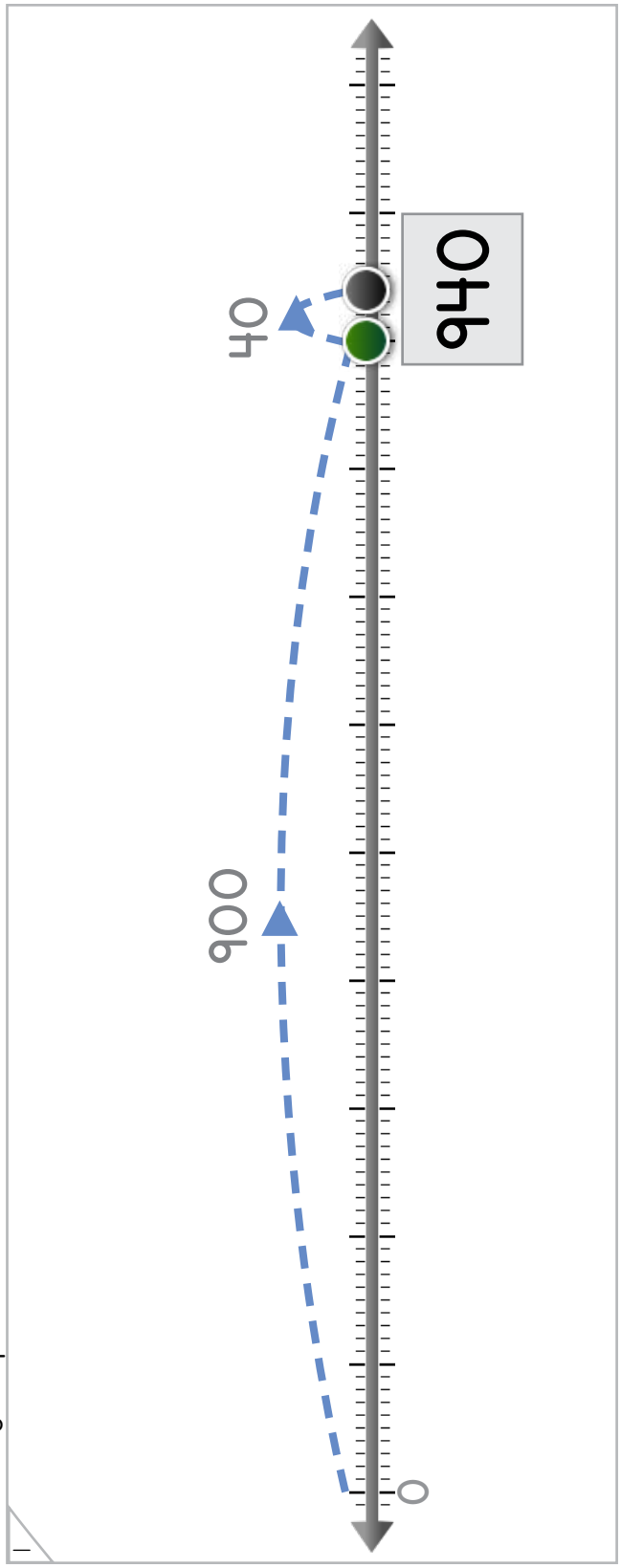

2

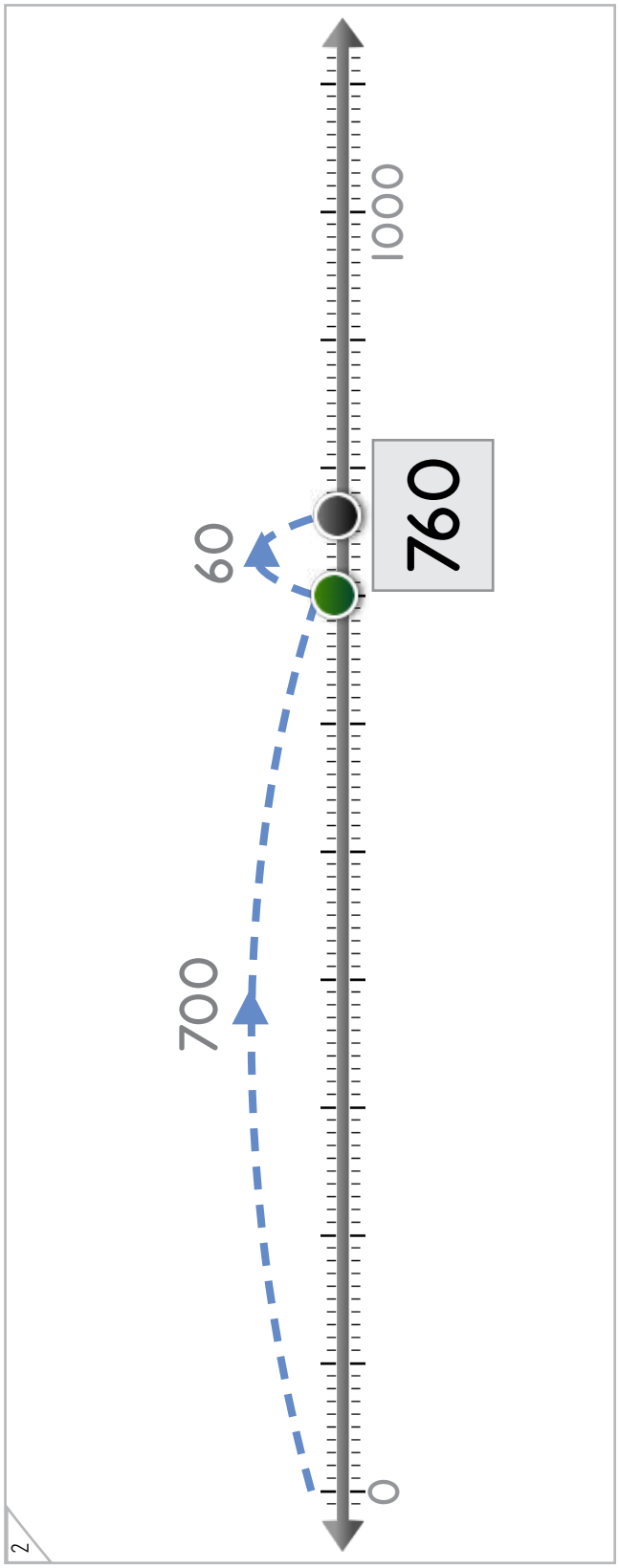

ANSWER KEY

Copyright © 2014 Symphony Learning LLC. Permission is granted to reproduce this sheet for classroom use.

Name: _____ Date: _____

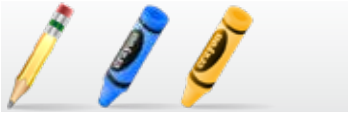

Manipulatives and Symbols

Draw dot cards and numbers to match.

ANSWER KEY

1

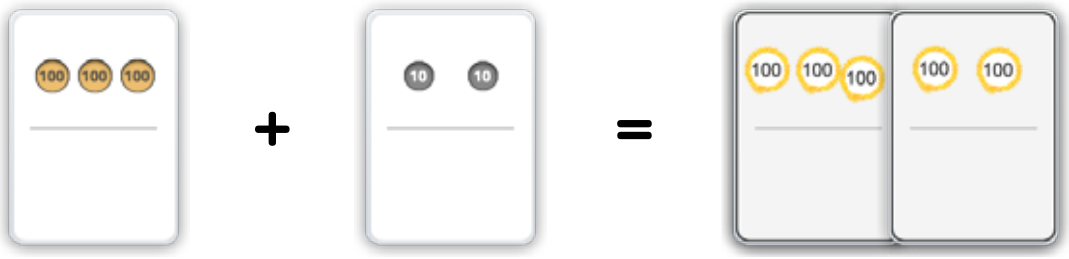

300 + 20 = 320

2

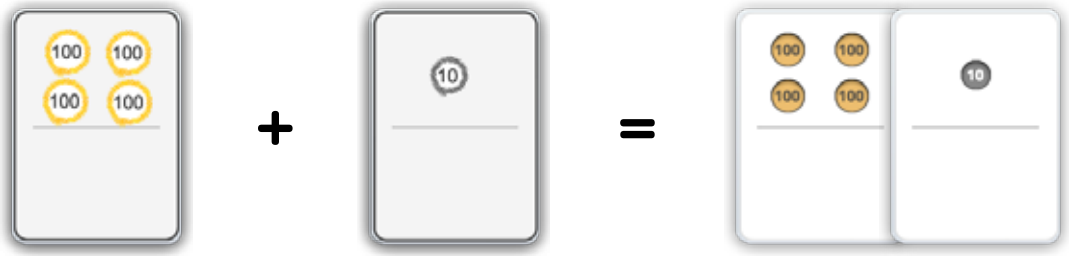

400 + 10 = 410

3

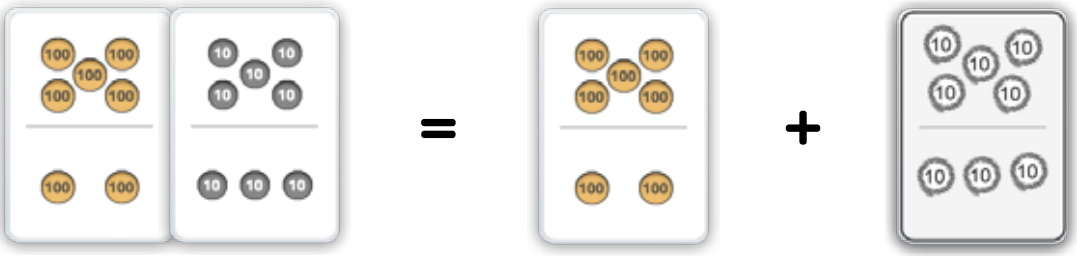

780 = 700 + 80

Copyright © 2014 Symphony Learning LLC. Permission is granted to reproduce this sheet for classroom use.

Name: _____ Date: _____

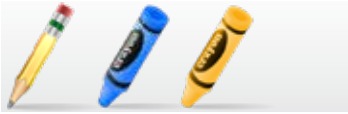

Manipulatives and Symbols

Draw jumping dots and numbers on the number line to match.

1

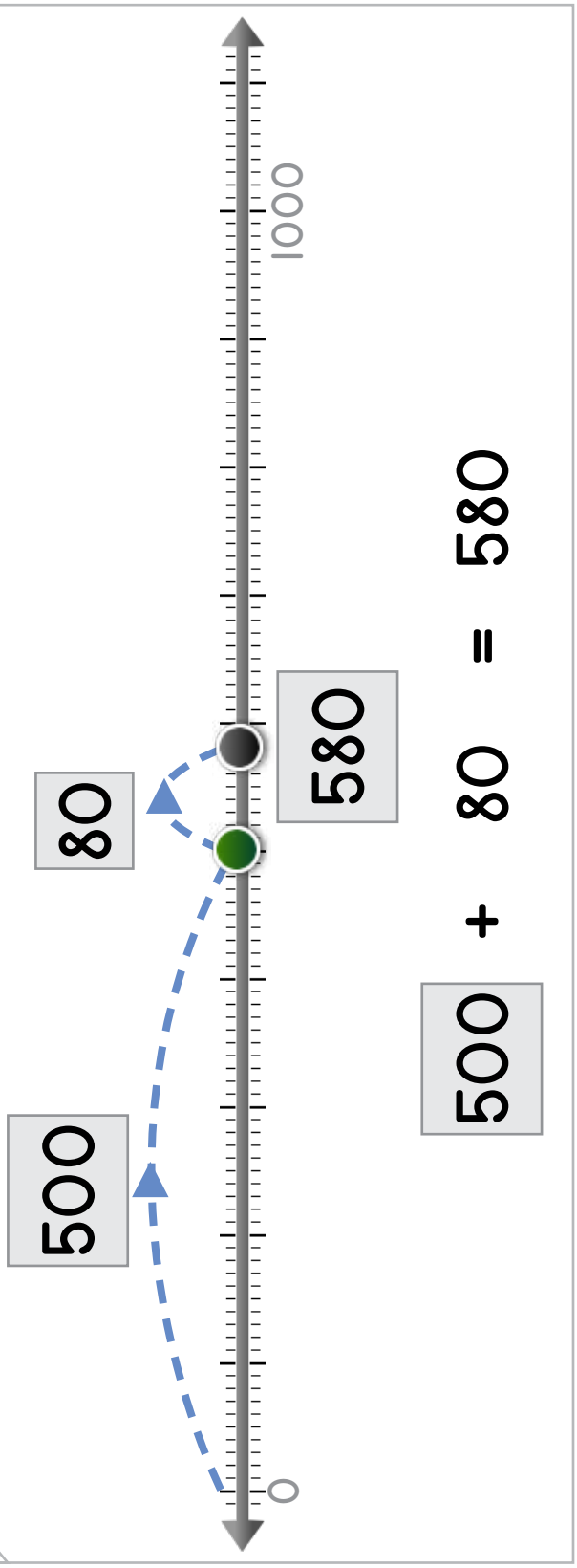

500 + 80 = 580

2

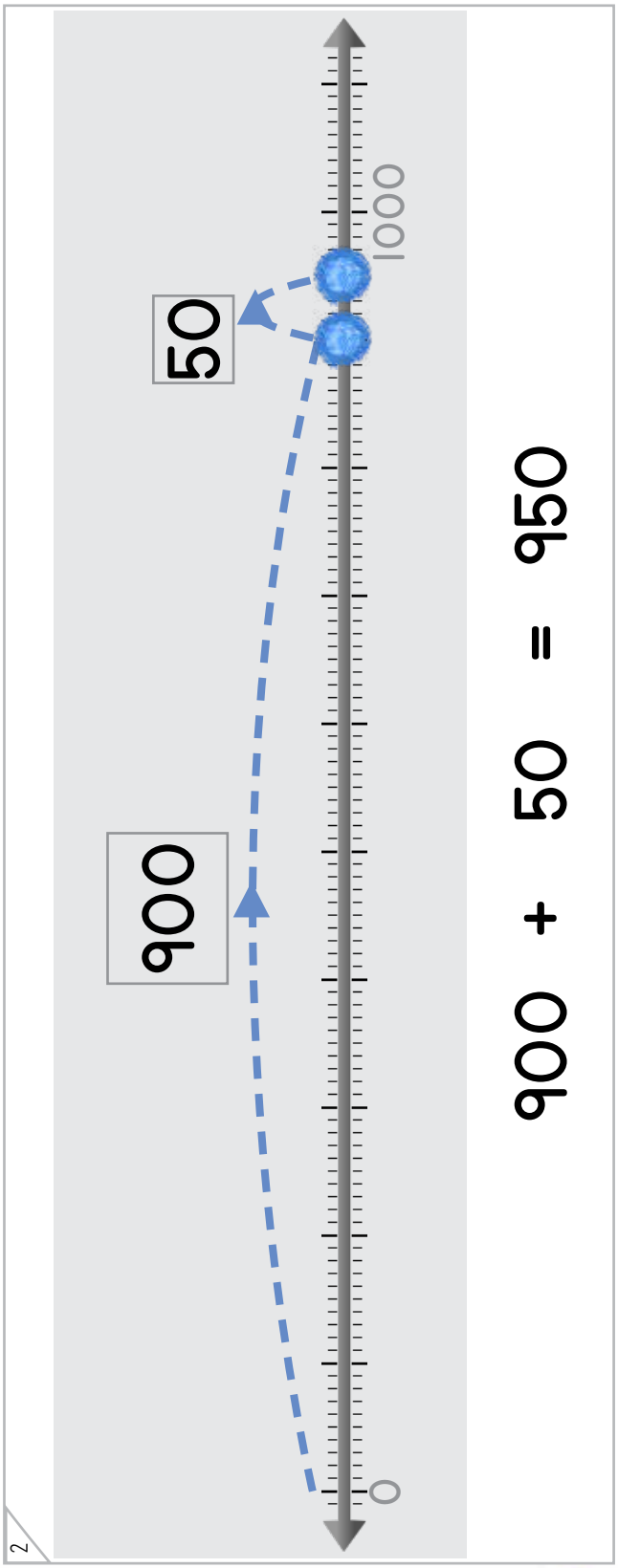

900 + 50 = 950

ANSWER KEY

Copyright © 2014 Symphony Learning LLC. Permission is granted to reproduce this sheet for classroom use.

Name: _____ Date: _____

Manipulatives and Symbols

Draw jumping dots and numbers to match.

1

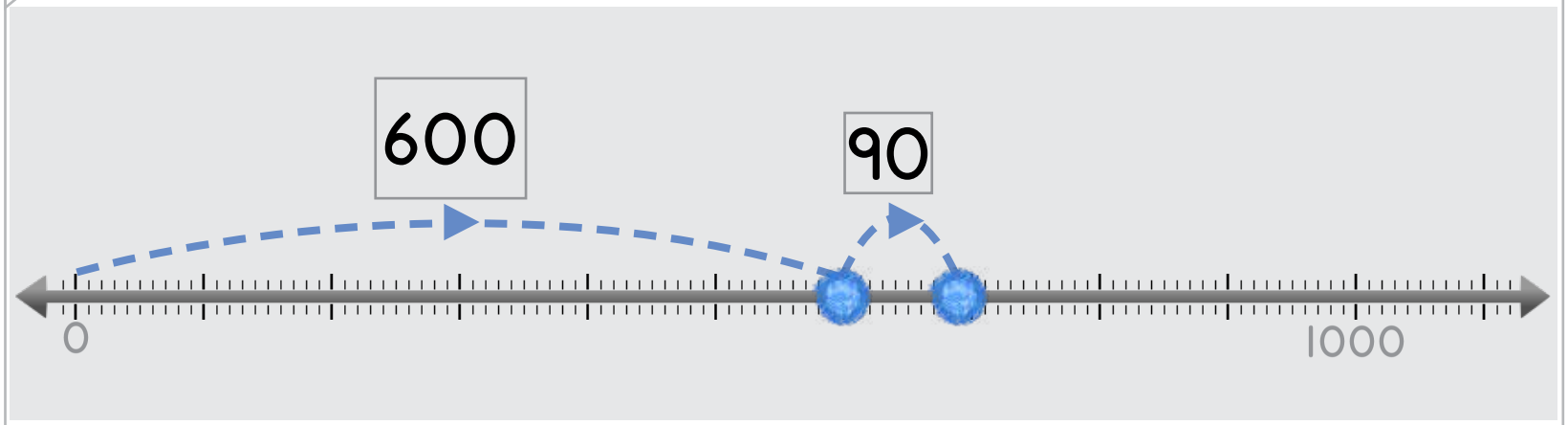

600 + 90 = 690

2

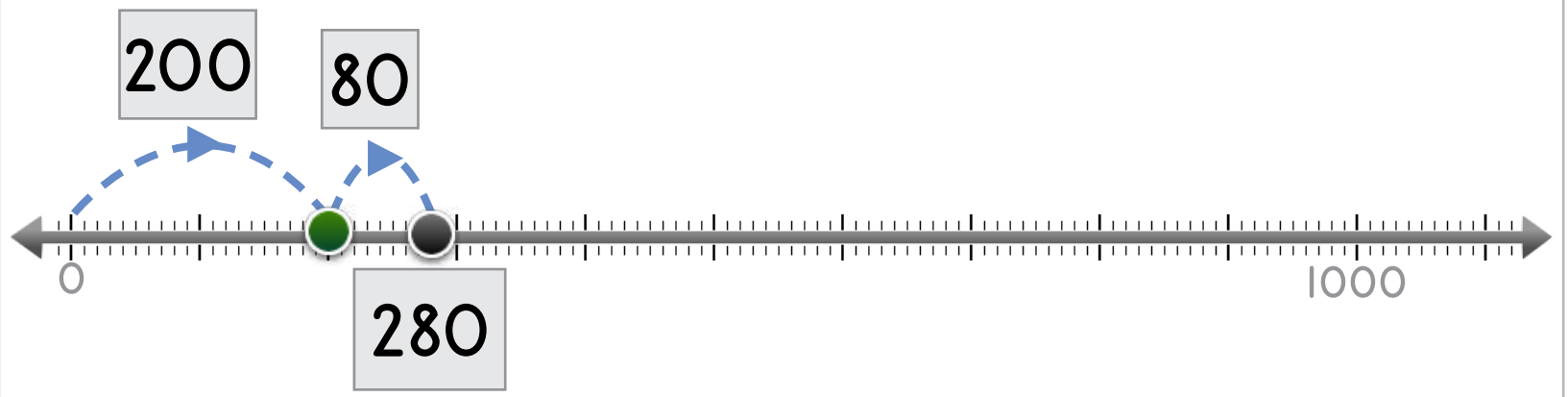

200 + 80 = 280

ANSWER KEY

Copyright © 2014 Symphony Learning LLC. Permission is granted to reproduce this sheet for classroom use.

Name: _____ Date: _____

Symbols

Complete each number fact.

ANSWER KEY

400 + 60 = **460**	**230** = 200 + 30
90 + 500 = **950**	40 + 800 = **840**
610 = 600 + 10	900 + 10 = **910**
100 + **10** = **110**	30 + **900** = **930**
multiple correct solutions are possible	multiple correct solutions are possible

Copyright © 2014 Symphony Learning LLC. Permission is granted to reproduce this sheet for classroom use.

Name: _____ Date: _____

Symbols

Complete each number fact.

700 + 70 = **770**	**230** = 200 + 30
400 + 60 = **460**	**390** = 300 + 90
90 + 500 = **950**	40 + 800 = **840**
80 + 800 = **880**	20 + 600 = **620**
610 = 600 + 10	900 + 70 = **970**
310 = 100 + 30	200 + 10 = **210**
100 + **9** = **109**	30 + **200** = **230**
multiple correct solutions are possible	multiple correct solutions are possible

ANSWER KEY

Copyright © 2014 Symphony Learning LLC. Permission is granted to reproduce this sheet for classroom use.

Name: _____ Date: _____

Word Problems

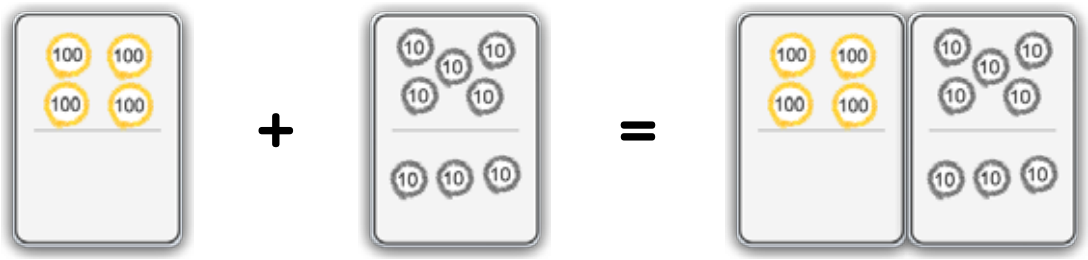

Read the story.

> 400 students and 80 teachers are watching the school play. How many people are watching the play in all?

ANSWER KEY

Draw dot cards to make a model for the story.

Write a number fact that matches your model.

400 + 80 = 480

Answer: 480 people

Copyright © 2014 Symphony Learning LLC. Permission is granted to reproduce this sheet for classroom use.

Name: _____ Date: _____

Word Problems

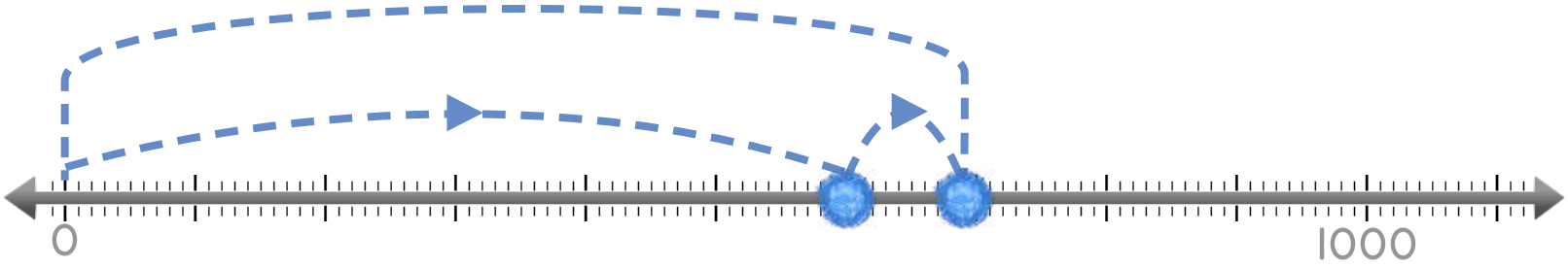

Read the story.

The grocery store received a shipment of 600 apples on Monday. On Tuesday 90 more apples arrived. How many apples in all did the grocery store receive on Monday and Tuesday?

Draw dots to make a model for the story.

Write a number fact that matches your model.

600 + 90 = 690

Answer: 690 apples

ANSWER KEY

Copyright © 2014 Symphony Learning LLC. Permission is granted to reproduce this sheet for classroom use.