Name: _____ Date: _____

Manipulatives

Draw a dot card that makes the dot cards the same when they are put together.

Example

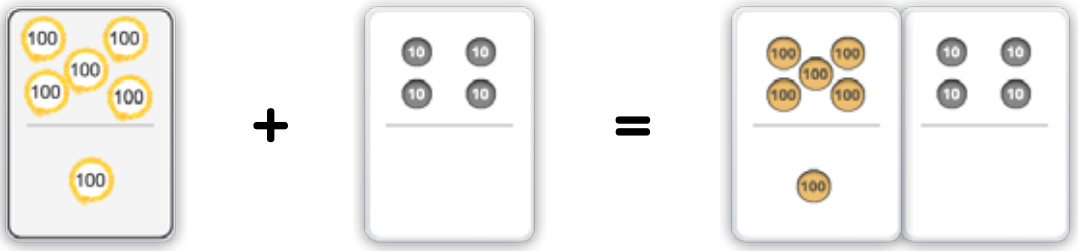

1

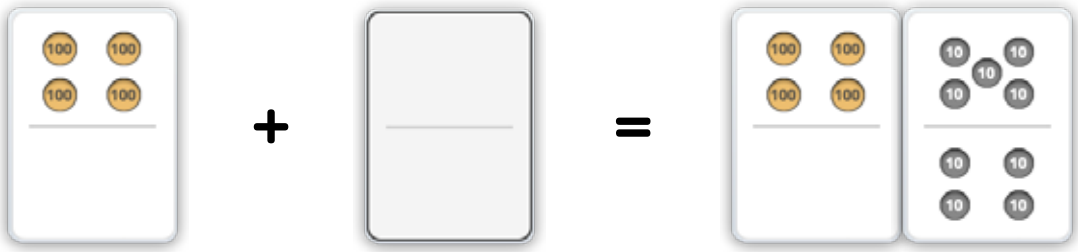

2

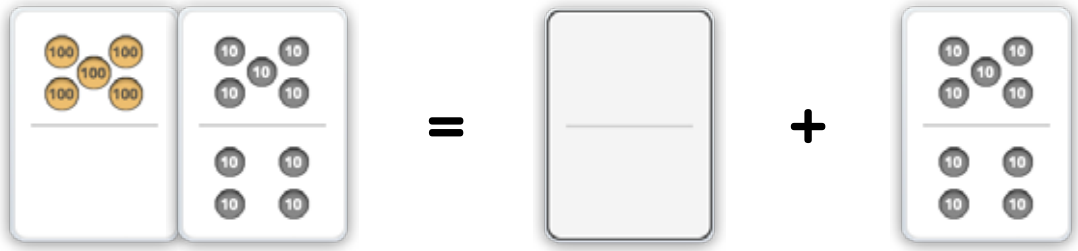

3

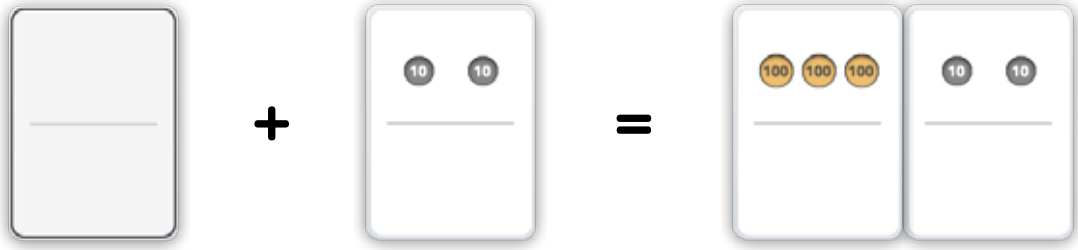

Copyright © 2014 Symphony Learning LLC. Permission is granted to reproduce this sheet for classroom use.

Name: _____ Date: _____

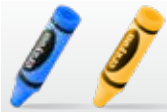

Manipulatives

How many spaces does the dot jump?

Example

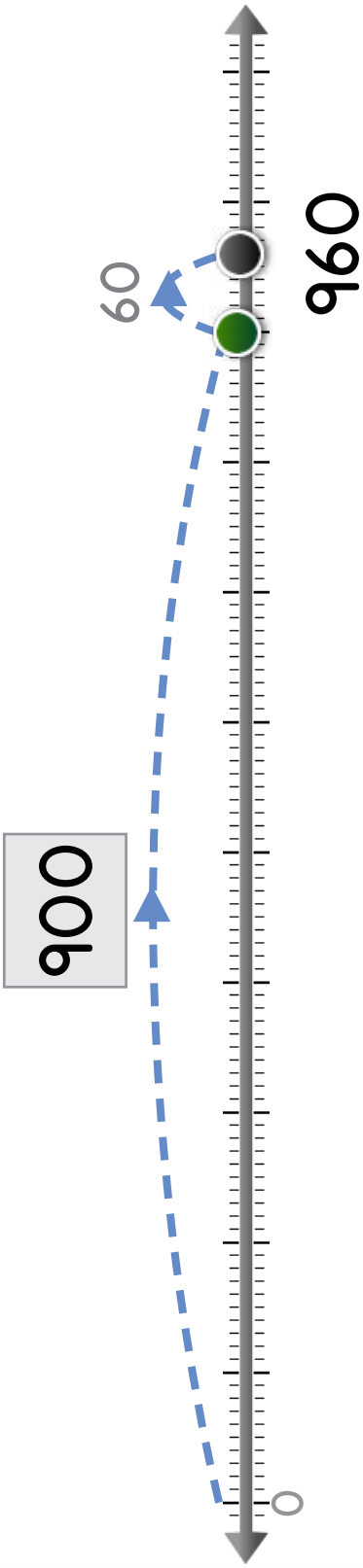

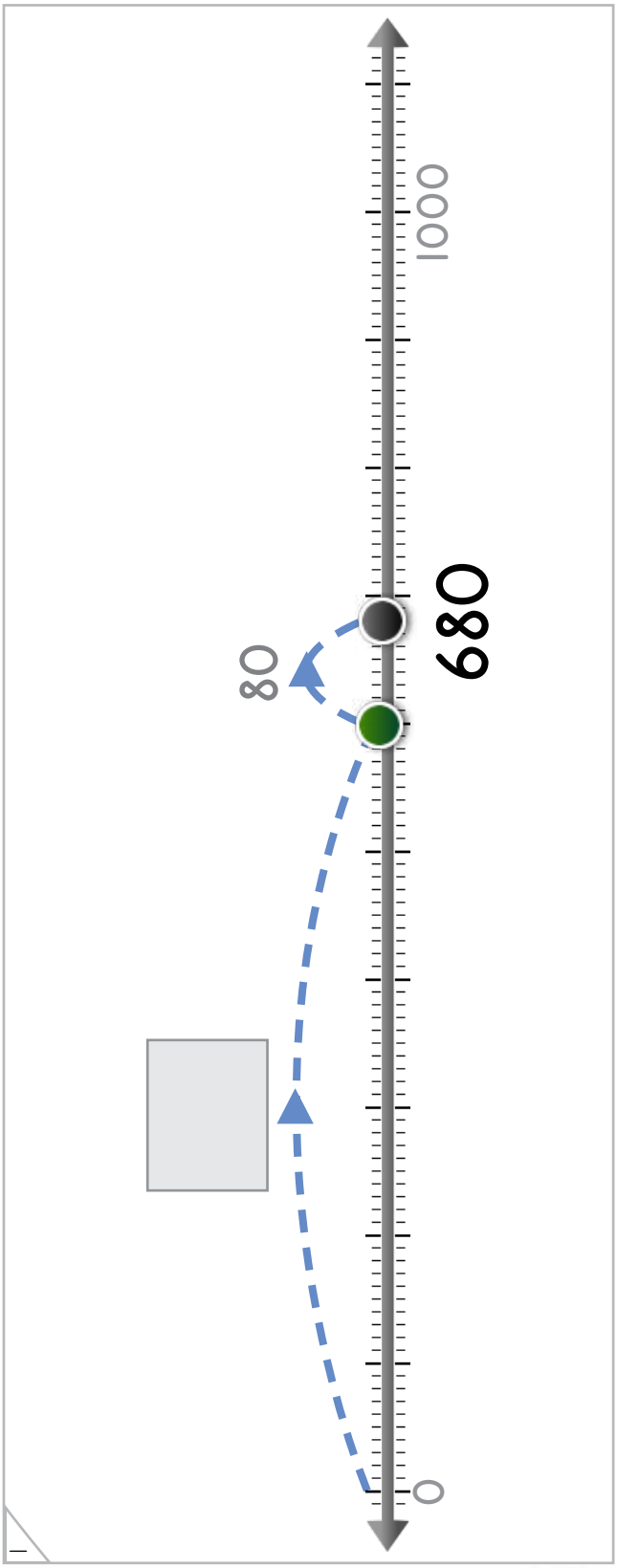

Copyright © 2014 Symphony Learning LLC. Permission is granted to reproduce this sheet for classroom use.

Name: _____ Date: _____

Manipulatives

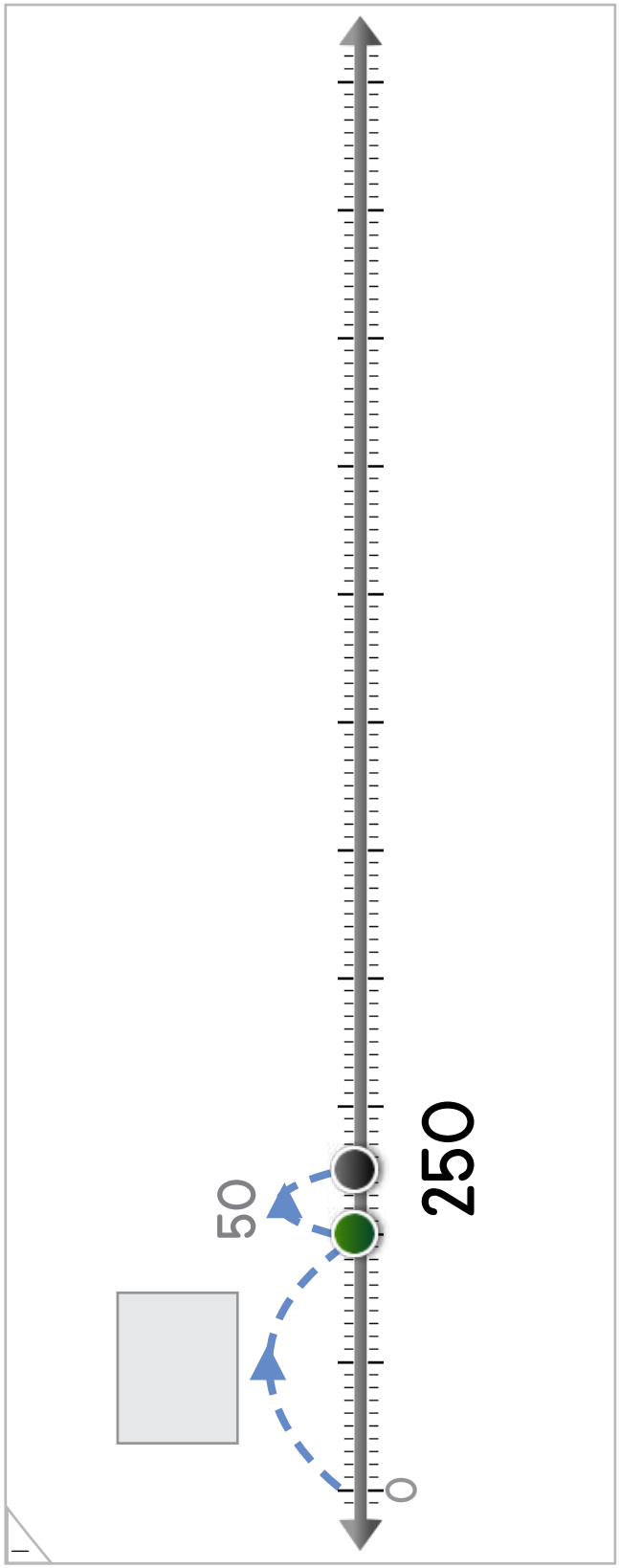

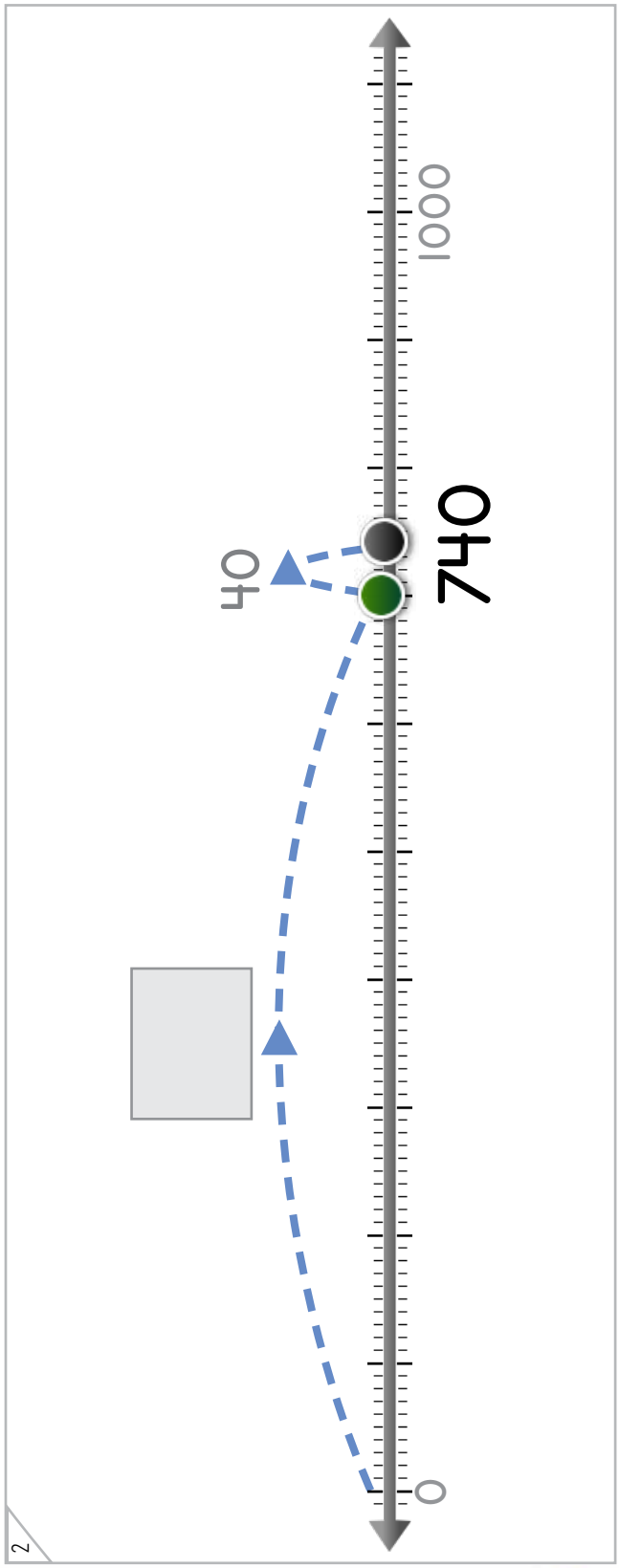

How many spaces does the dot jump?

Copyright © 2014 Symphony Learning LLC. Permission is granted to reproduce this sheet for classroom use.

Name: _____ Date: _____

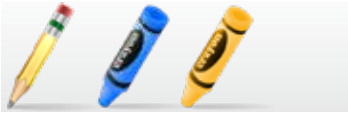

Manipulatives and Symbols

Draw dot cards and numbers to match.

1

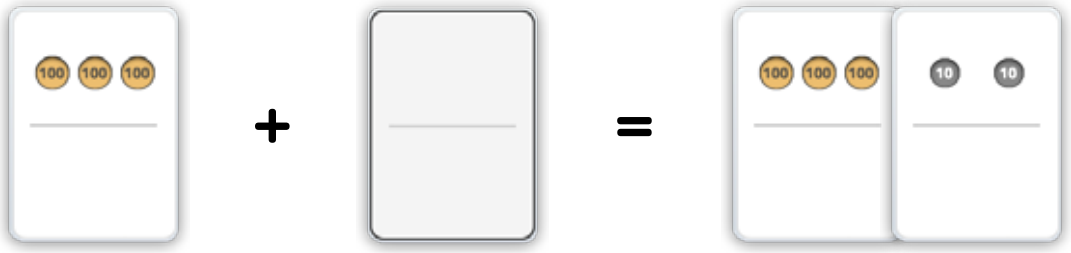

+ 20 = 320

2

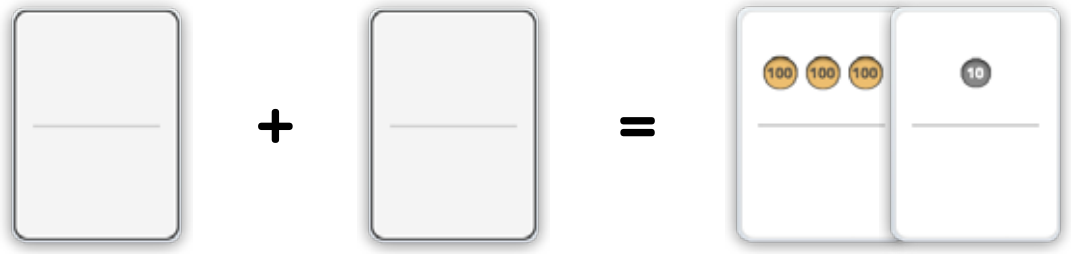

300 + 10 = 310

3

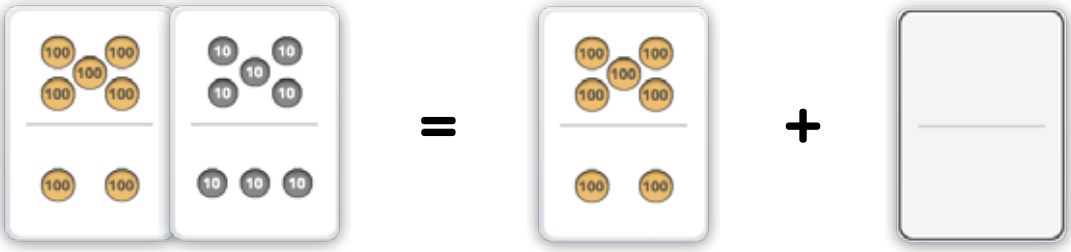

780 = _____ + _____

Copyright © 2014 Symphony Learning LLC. Permission is granted to reproduce this sheet for classroom use.

Draw jumping dots and numbers on the number line to match.

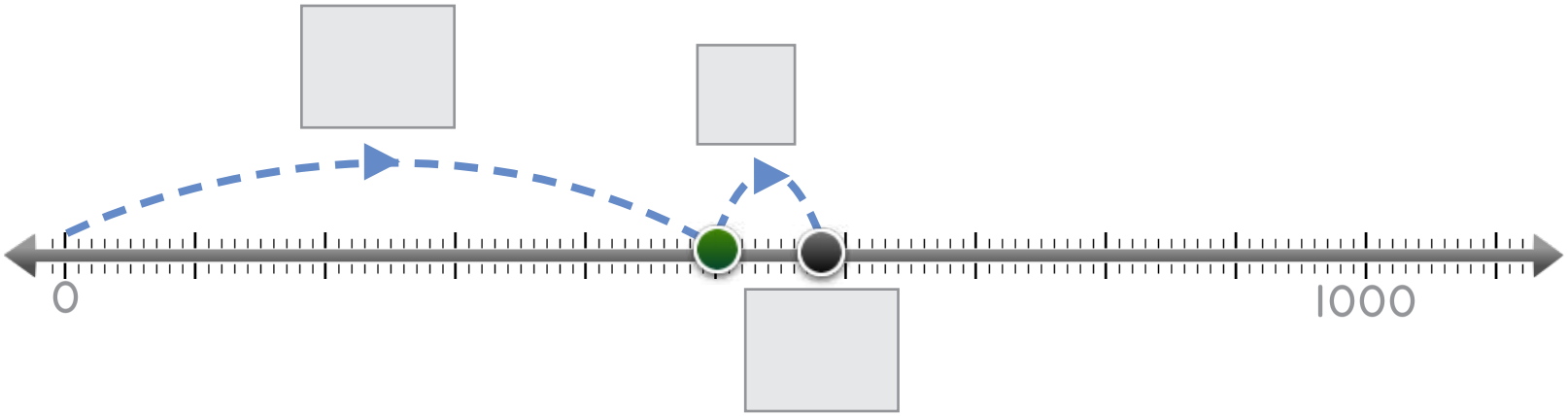

+ 80 = 580

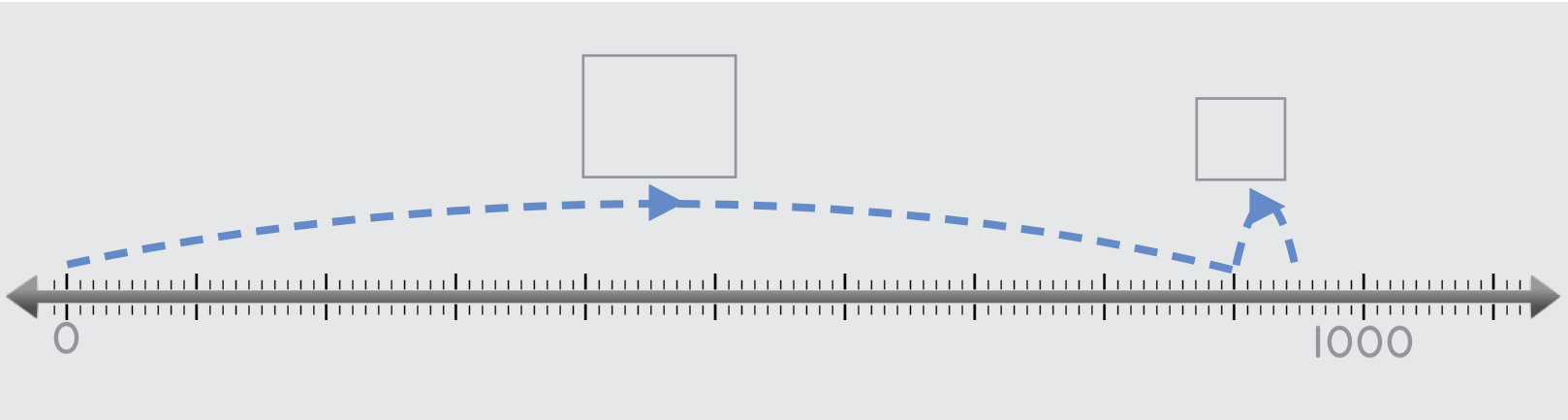

900 + 50 = 950

Copyright © 2014 Symphony Learning LLC. Permission is granted to reproduce this sheet for classroom use.

Name: _____ Date: _____

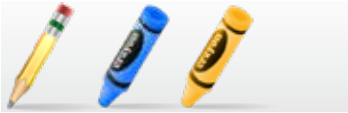

Manipulatives and Symbols

Draw jumping dots and numbers to match.

1

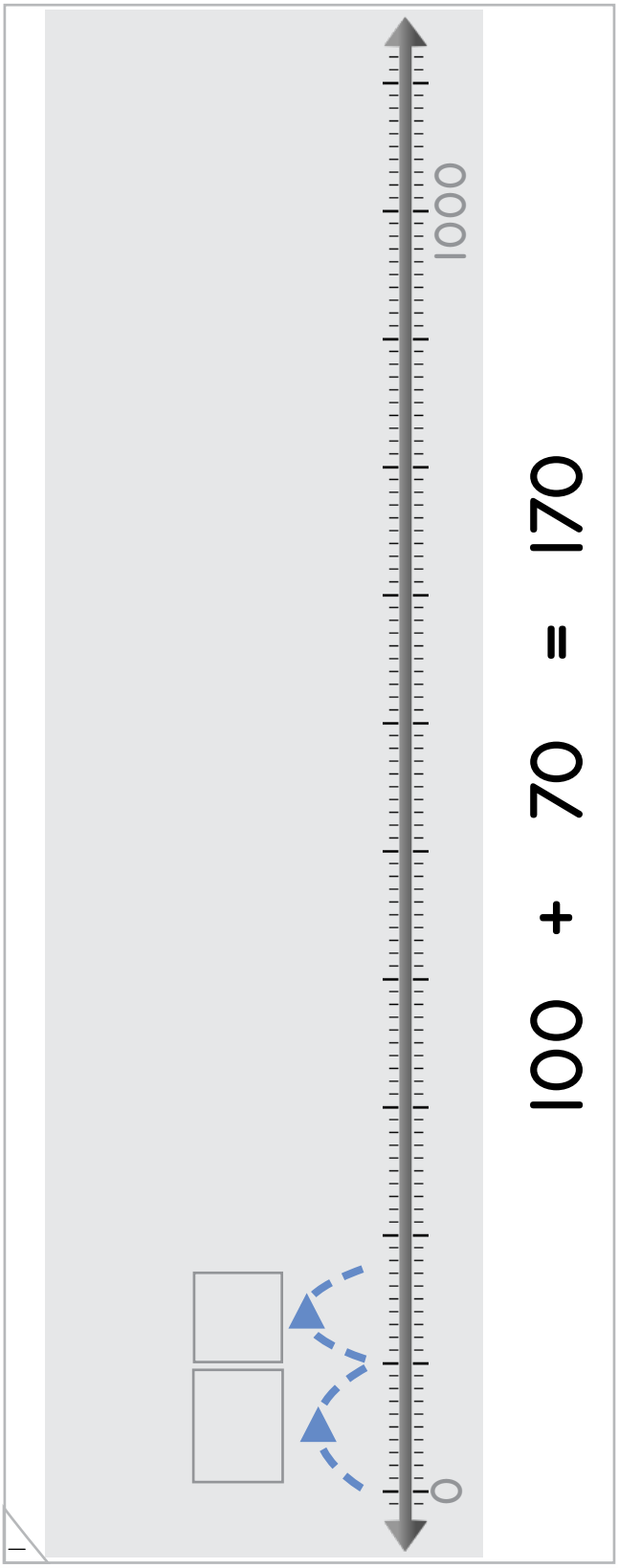

100 + 70 = 170

2

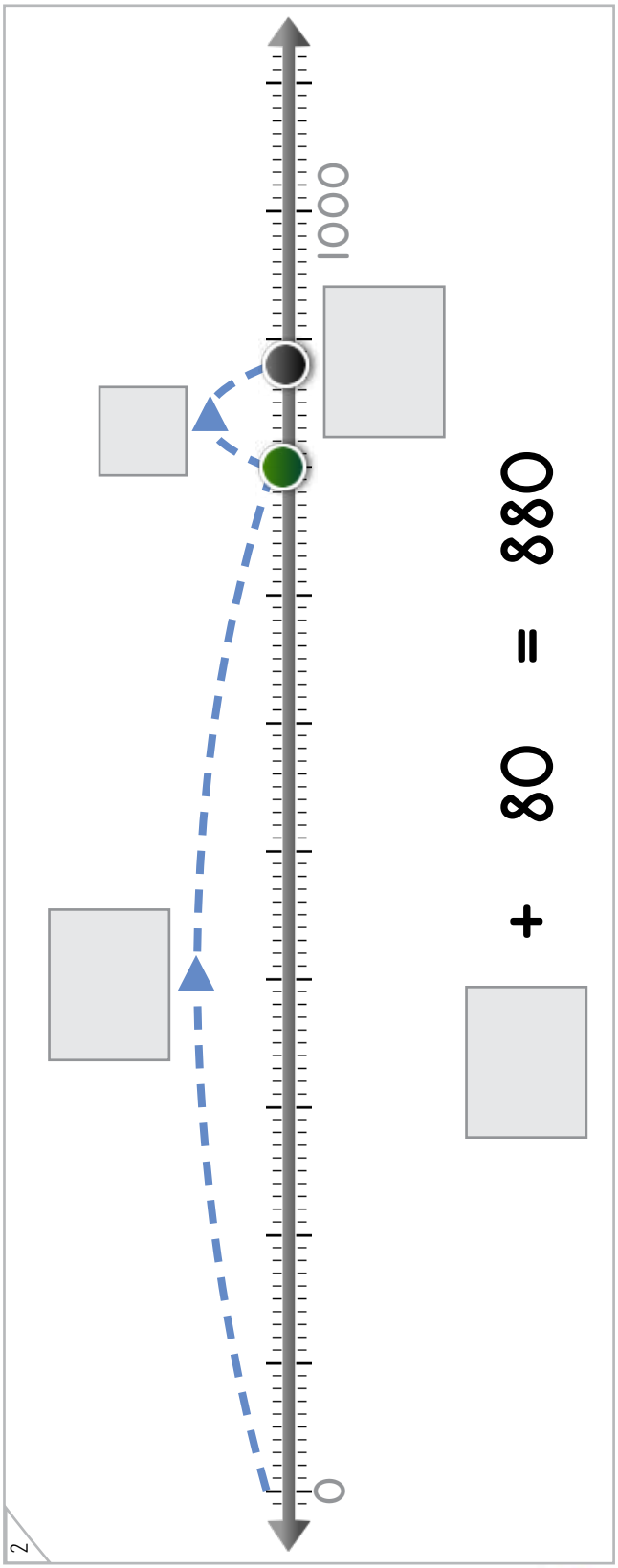

+ 80 = 880

Copyright © 2014 Symphony Learning LLC. Permission is granted to reproduce this sheet for classroom use.

Name: _____ Date: _____

Symbols

Complete each number fact.

400	+	☐	=	460
☐	+	800	=	870
950	=	☐	+	50
500	+	☐	=	520
610	=	☐	+	10
900	+	☐	=	990
☐	+	300	=	340
720	=	☐	+	700
☐	+	☐	=	230

Copyright © 2014 Symphony Learning LLC. Permission is granted to reproduce this sheet for classroom use.

Name: _____ Date: _____

Symbols

Complete each number fact.

200	+	☐	=	260
☐	+	900	=	970
850	=	☐	+	50
700	+	☐	=	720
310	=	☐	+	10
90	+	☐	=	290
☐	+	40	=	540
440	=	☐	+	40
☐	+	☐	=	130

Copyright © 2014 Symphony Learning LLC. Permission is granted to reproduce this sheet for classroom use.

Name: _____ Date: _____

Word Problems

Read the story.

> 500 students were attending the school play. How many more students need to attend to make the total students attending equal 570?

Draw dot cards to make a model for the story.

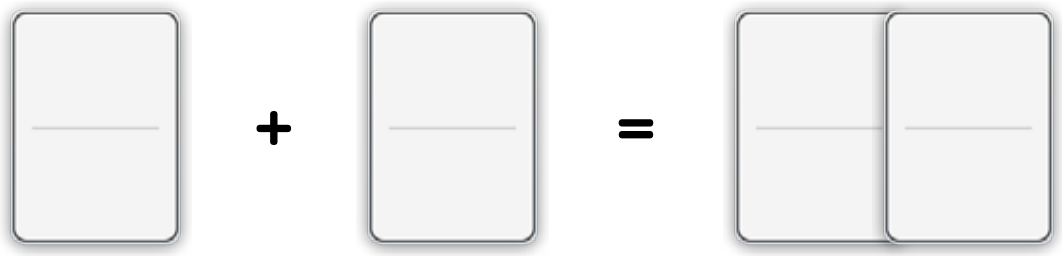

Write a number fact that matches your model.

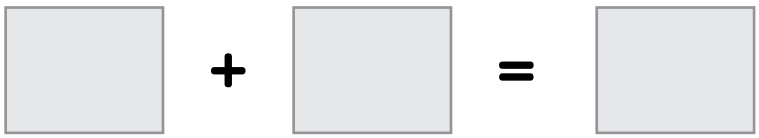

Answer: _____

Copyright © 2014 Symphony Learning LLC. Permission is granted to reproduce this sheet for classroom use.

Read the story.

A baby elephant weighed 700 pounds. How many more pounds does it need to gain to weigh 780?

Draw dots to make a model for the story.

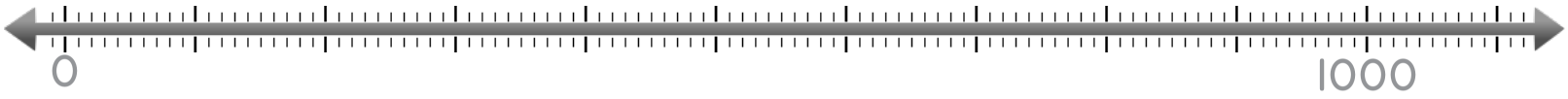

Write a number fact that matches your model.

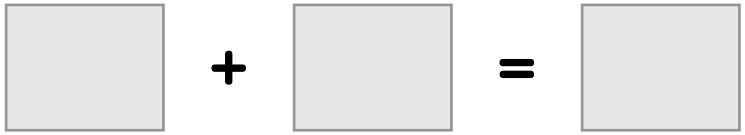

Answer: _____

Copyright © 2014 Symphony Learning LLC. Permission is granted to reproduce this sheet for classroom use.