Name: _____ Date: _____

Draw dot cards to complete the number problem.

Manipulatives

Example

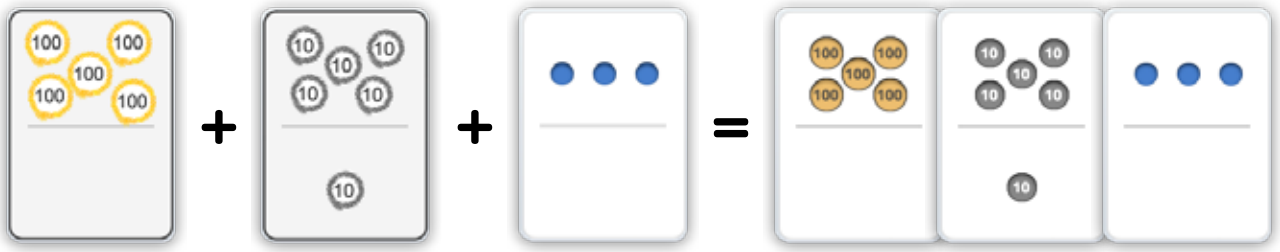

ANSWER KEY

1

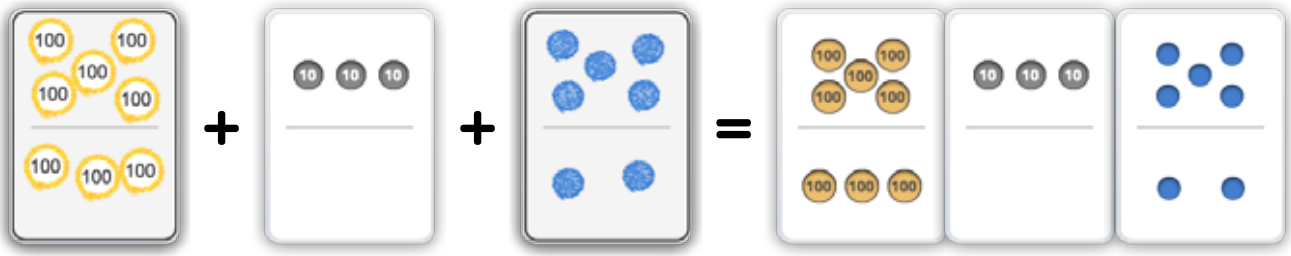

2

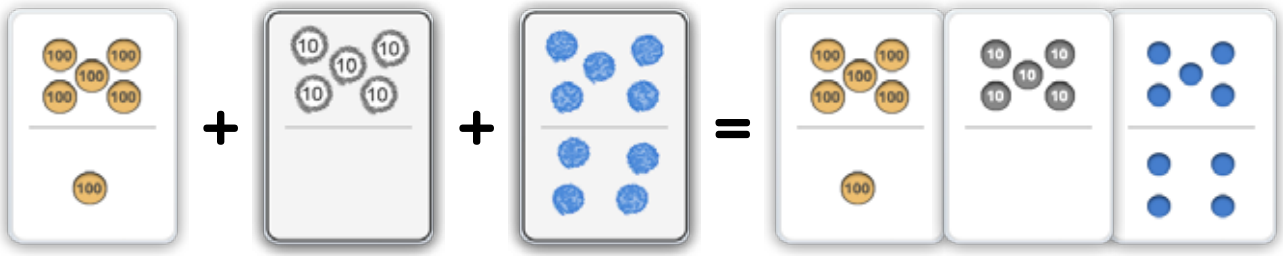

3

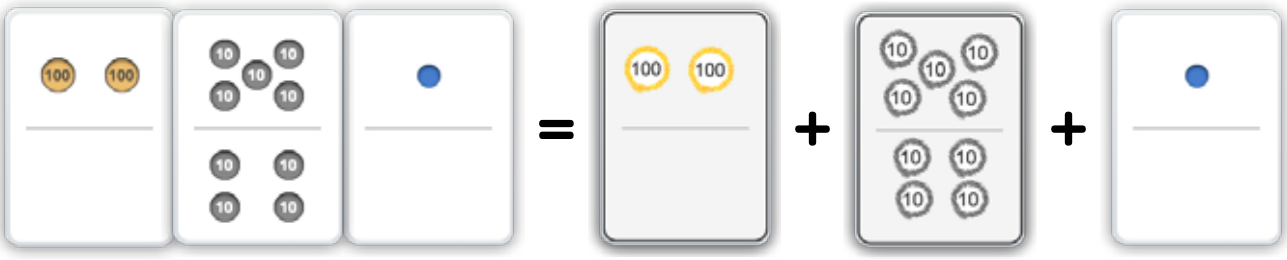

Copyright © 2014 Symphony Learning LLC. Permission is granted to reproduce this sheet for classroom use.

Name: _____ Date: _____

Write numbers to complete the number problem.

Example

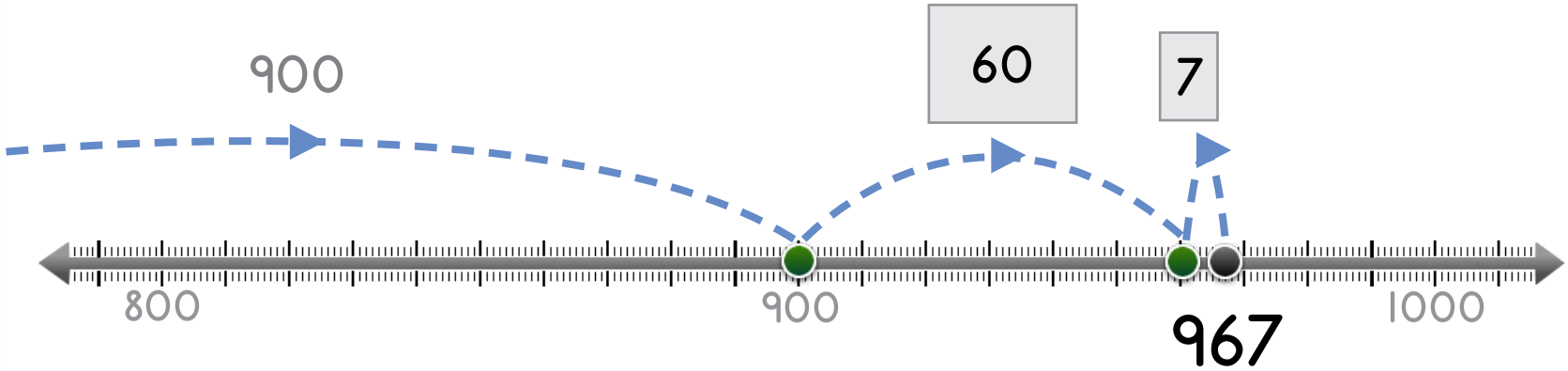

1

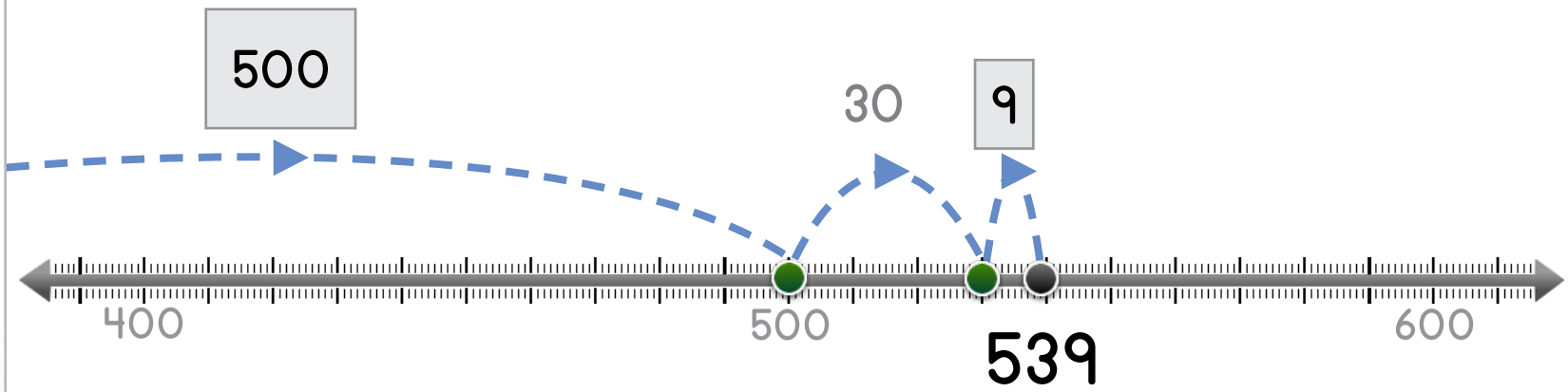

Manipulatives

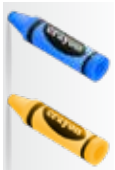

ANSWER KEY

Copyright © 2014 Symphony Learning LLC. Permission is granted to reproduce this sheet for classroom use.

Name: _____ Date: _____

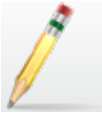

Symbols

Complete each number fact.

666	=	600	+	60	+	6
900	+	90	+	9	=	999
283	=	200	+	80	+	3
719	=	700	+	10	+	9
400	+	70	+	8	=	478
395	=	300	+	90	+	5
800	+	70	+	2	=	872
481	=	400	+	80	+	1
226	=	200	+	20	+	6

Copyright © 2014 Symphony Learning LLC. Permission is granted to reproduce this sheet for classroom use.

Name: _____ Date: _____

Symbols

Complete each number fact.

ANSWER KEY

762	=	700	+	60	+	2
500	+	80	+	9	=	589
311	=	300	+	10	+	1
893	=	800	+	90	+	3
400	+	0	+	2	=	402
395	=	300	+	90	+	5
600	+	30	+	7	=	637
481	=	400	+	80	+	1
226	=	200	+	20	+	6

Copyright © 2014 Symphony Learning LLC. Permission is granted to reproduce this sheet for classroom use.