Name: _____ Date: _____

Divide each bar into equal parts.

Manipulatives

ANSWER KEY

Example

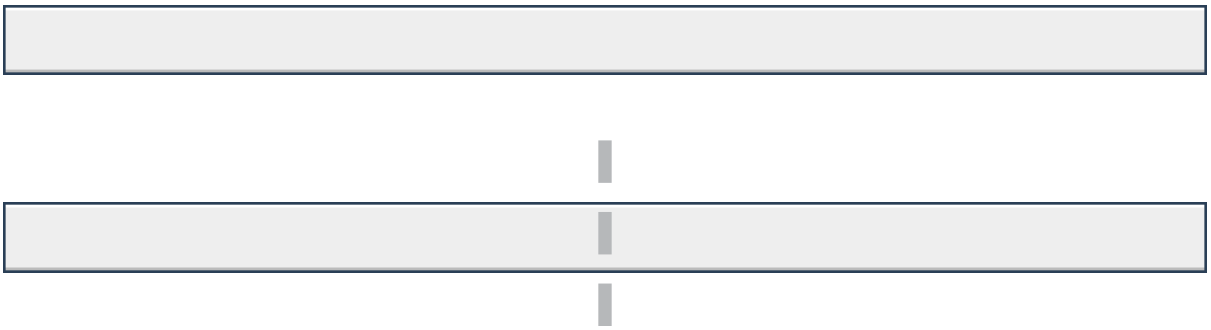

Divide the bar into halves.

1

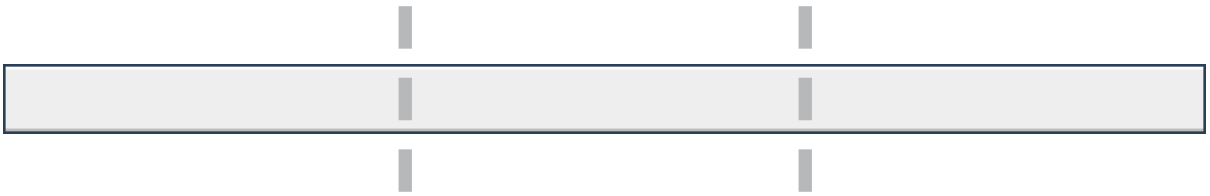

Divide the bar into thirds.

2

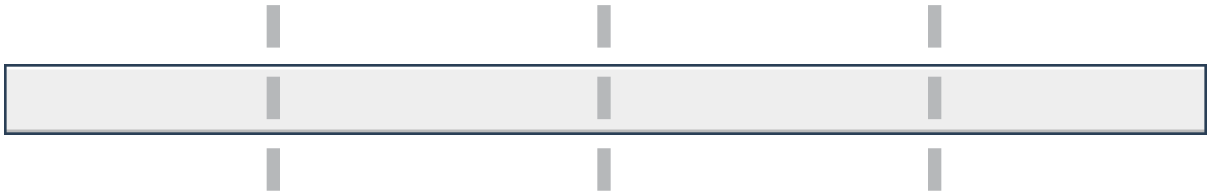

Divide the bar into quarters.

Copyright © 2014 Symphony Learning LLC. Permission is granted to reproduce this sheet for classroom use.

Name: _____ Date: _____

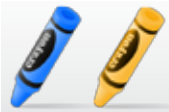

Manipulatives

Divide the number line into equal parts

Example

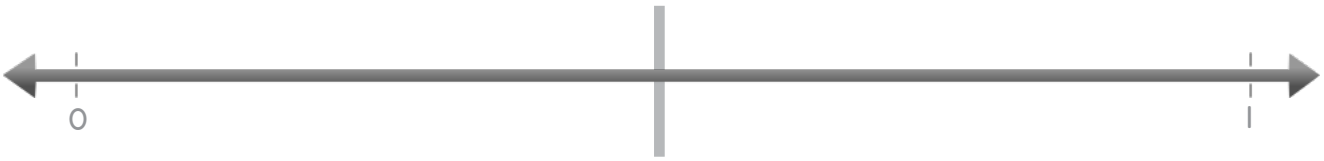

ANSWER KEY

Divide the number line into halves.

1

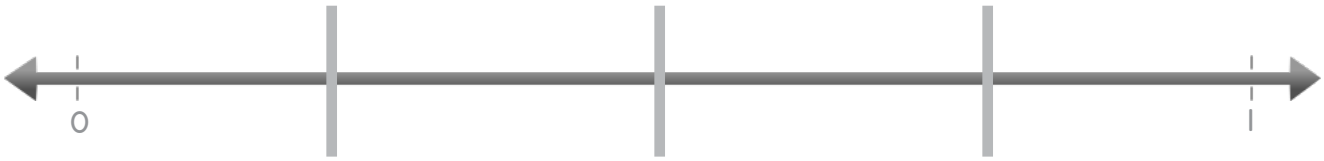

Divide the number line into quarters.

2

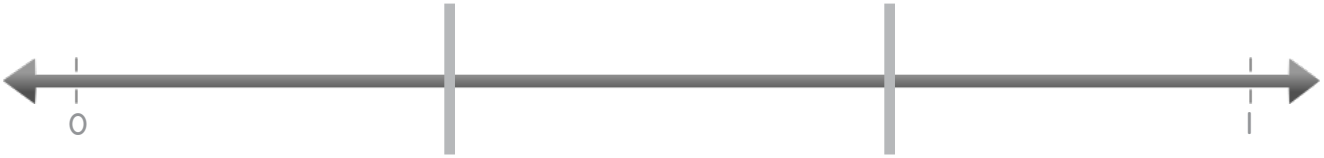

Divide the number line into thirds.

Copyright © 2014 Symphony Learning LLC. Permission is granted to reproduce this sheet for classroom use.

Name: _____ Date: _____

Divide the box into equal parts

Manipulatives

Example

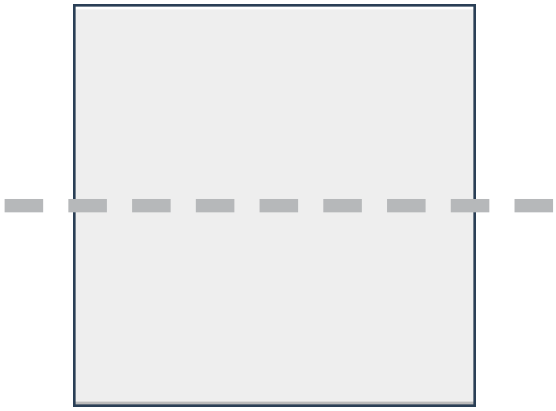

Divide the box into halves.

ANSWER KEY

1

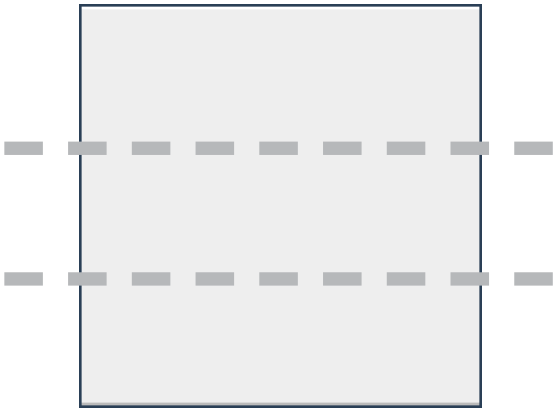

Divide the box into thirds.

2

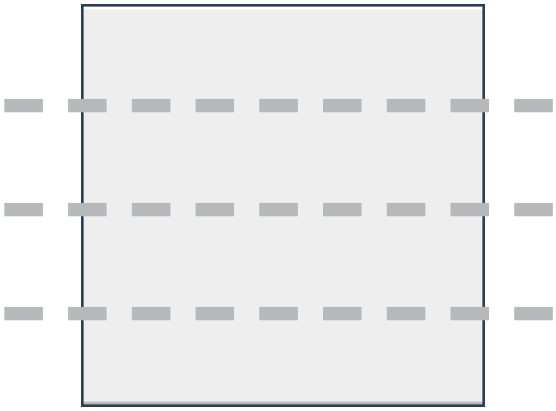

Divide the box into quarters.

Copyright © 2014 Symphony Learning LLC. Permission is granted to reproduce this sheet for classroom use.