Name: _____ Date: _____

Draw the missing fraction bar and number.

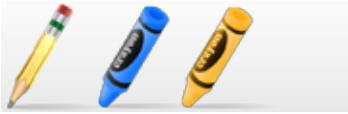

Manipulatives and Symbols

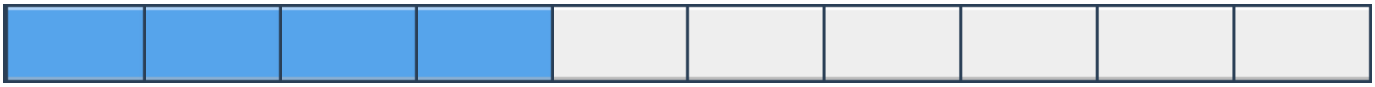

Example

0.4

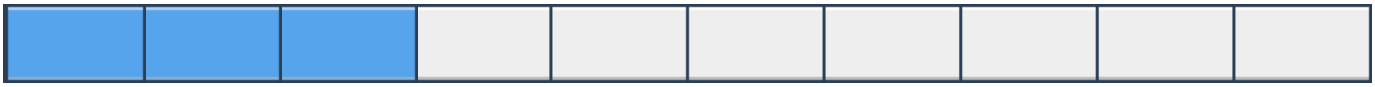

0.3

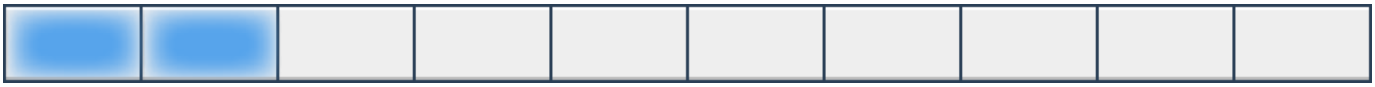

0.2

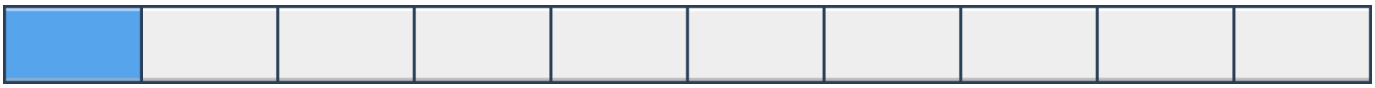

0.1

1

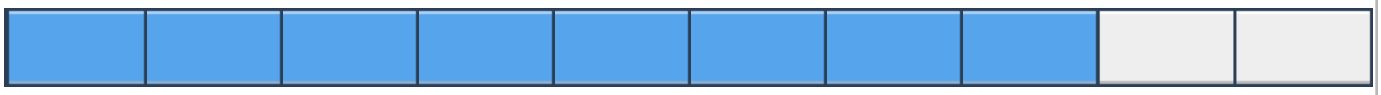

0.8

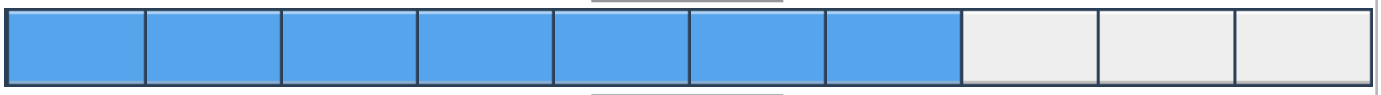

0.7

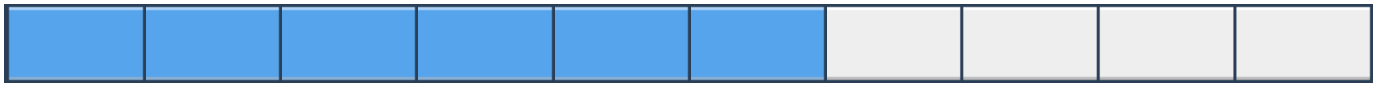

0.6

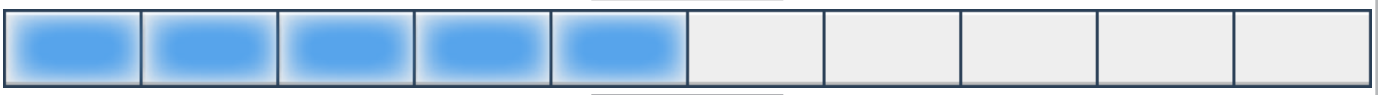

0.5

ANSWER KEY

Copyright © 2014 Symphony Learning LLC. Permission is granted to reproduce this sheet for classroom use.

Name: _____ Date: _____

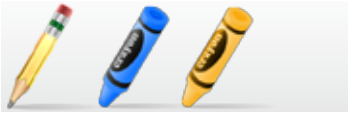

Draw the missing fraction bar and number.

Manipulatives and Symbols

1

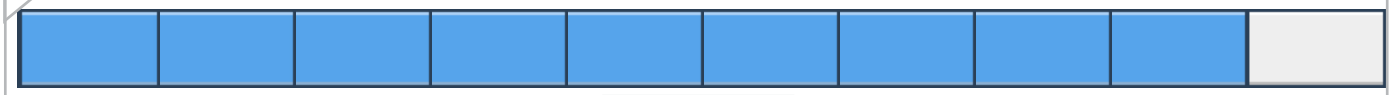

0.9

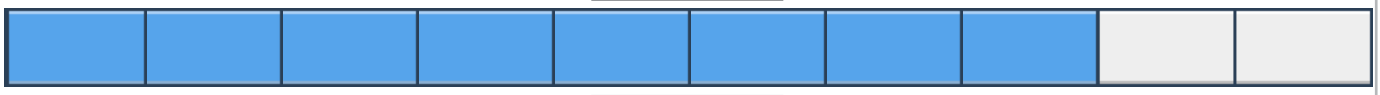

0.8

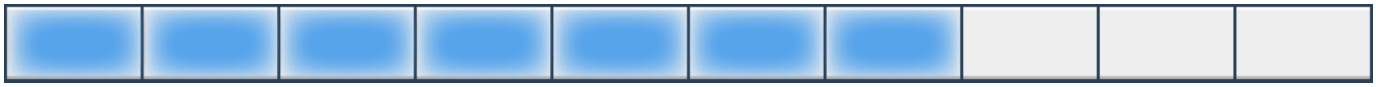

0.7

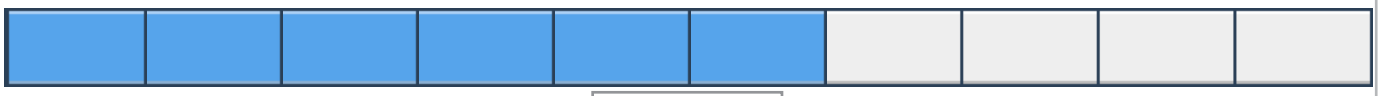

0.6

2

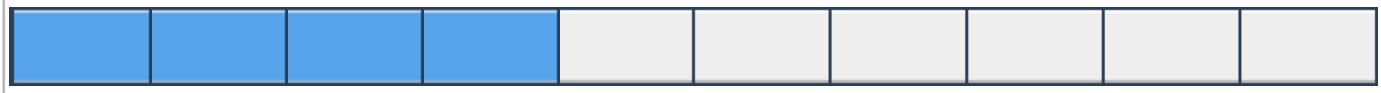

0.4

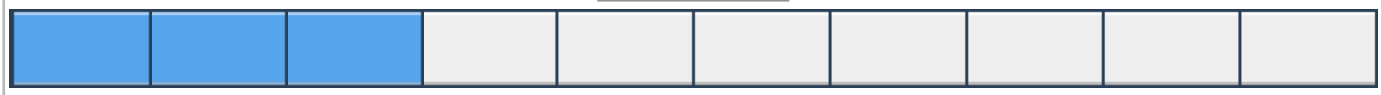

0.3

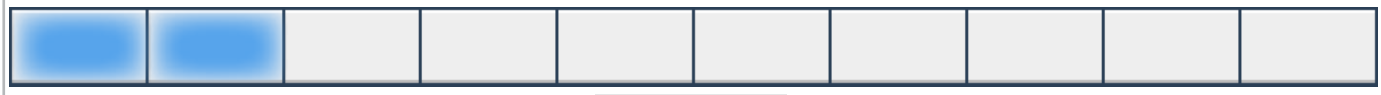

0.2

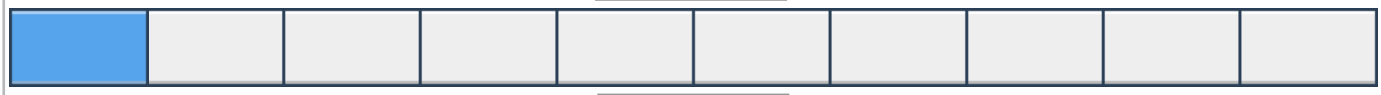

0.1

ANSWER KEY

Copyright © 2014 Symphony Learning LLC. Permission is granted to reproduce this sheet for classroom use.

Name: _____ Date: _____

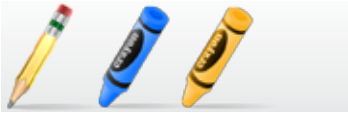

Draw the missing fraction bar and number.

Manipulatives and Symbols

1

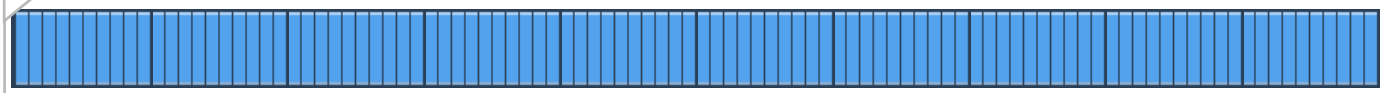

1.00

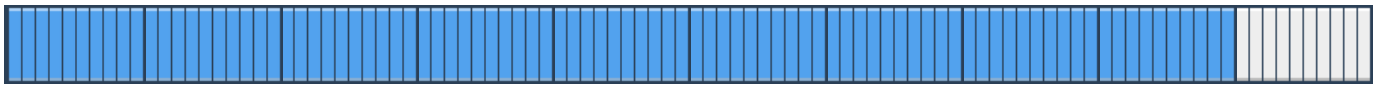

0.90

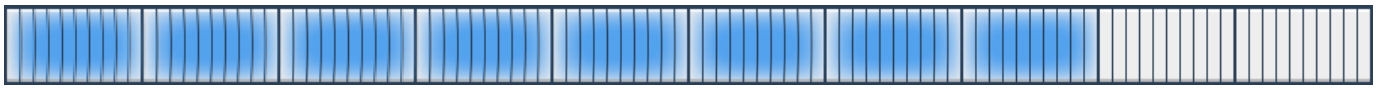

0.80

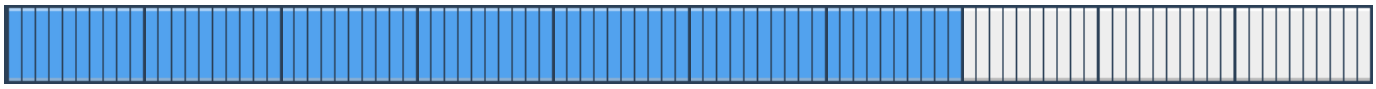

0.70

2

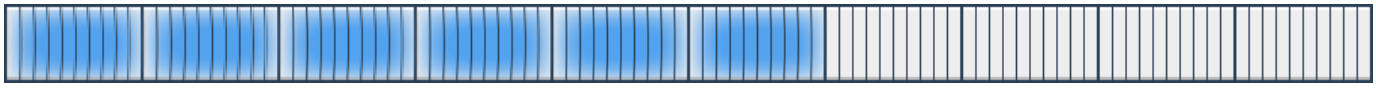

0.60

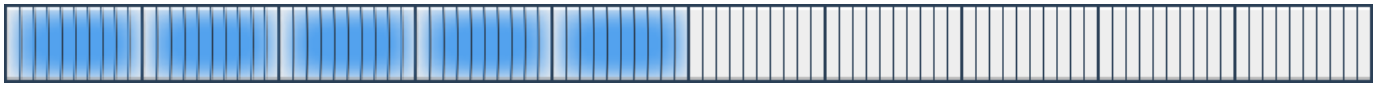

0.50

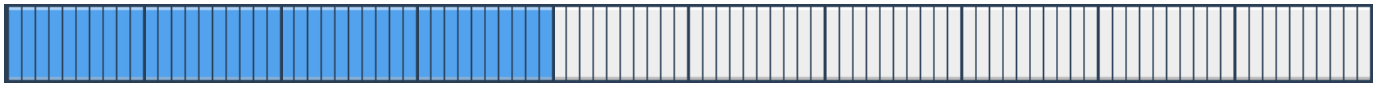

0.40

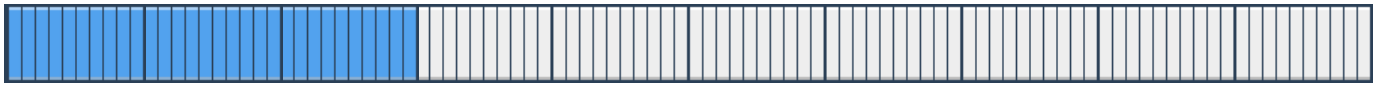

0.30

ANSWER KEY

Copyright © 2014 Symphony Learning LLC. Permission is granted to reproduce this sheet for classroom use.

Name: _____ Date: _____

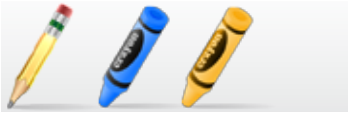

Manipulatives and Symbols

Write the missing decimals on each number line.

ANSWER KEY

Example

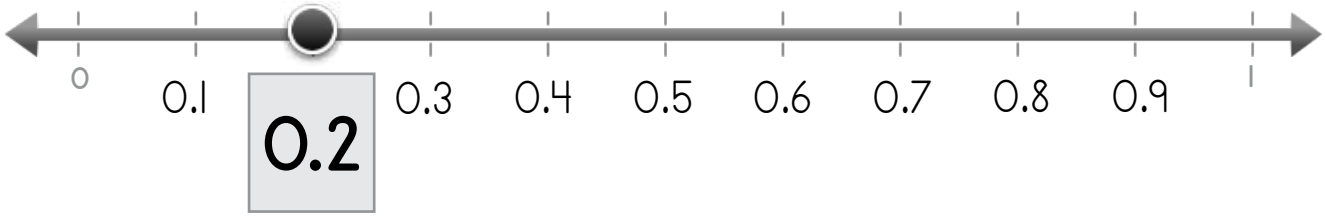

1

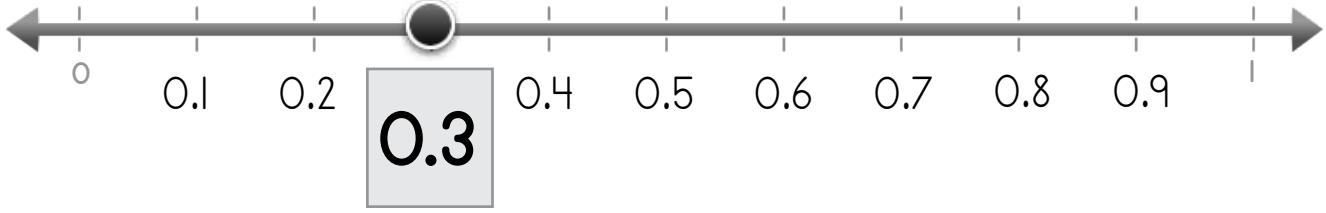

2

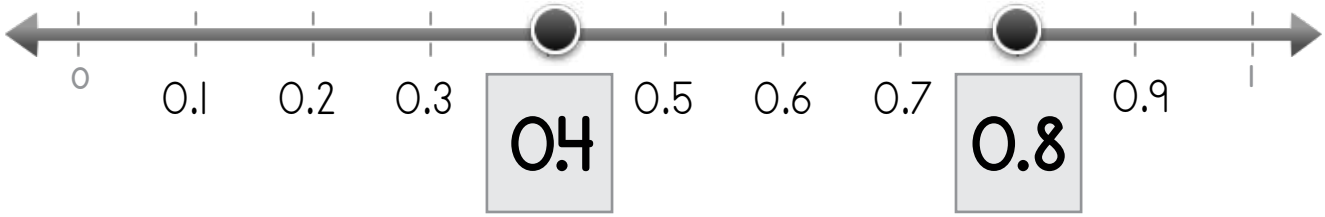

3

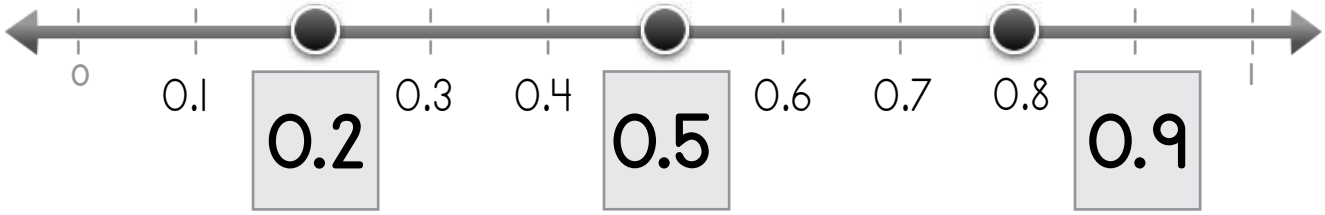

Copyright © 2014 Symphony Learning LLC. Permission is granted to reproduce this sheet for classroom use.

Name: _____ Date: _____

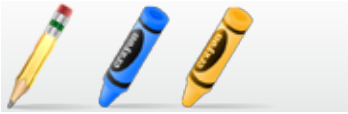

Manipulatives and Symbols

Write the missing decimals on each number line.

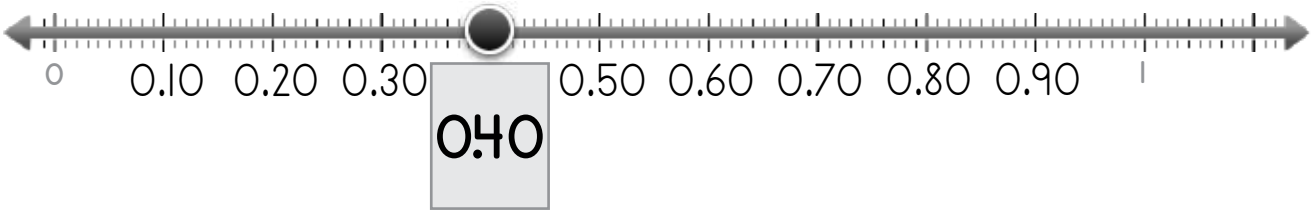

Example

ANSWER KEY

1

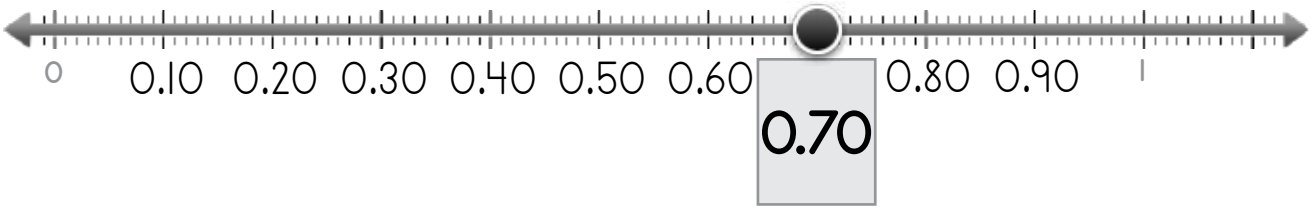

2

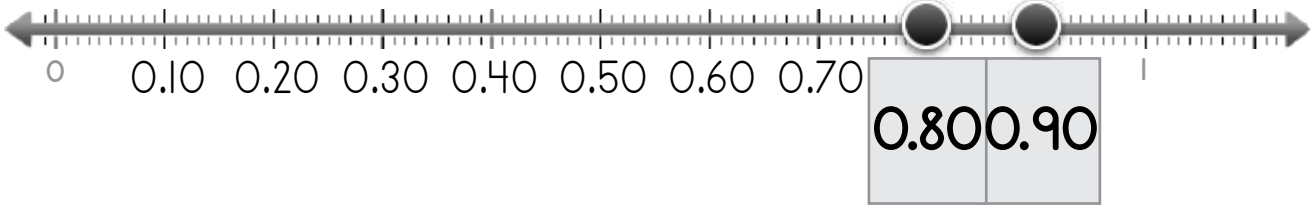

3

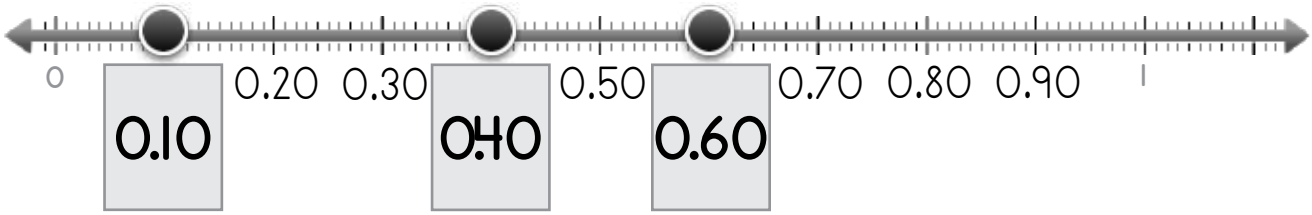

Copyright © 2014 Symphony Learning LLC. Permission is granted to reproduce this sheet for classroom use.

Name: _____ Date: _____

Symbols

Write the missing number.

ANSWER KEY

0.1 , **0.2** , 0.3 , **0.4**

0.4 , **0.3** , 0.2 , 0.1 , **0.0**

0.1 , **0.2** , 0.3 , **0.4** , 0.5 , **0.6**

0.9 , 0.8 , 0.7 , **0.6** , 0.5 , 0.4 , **0.3**

Copyright © 2014 Symphony Learning LLC. Permission is granted to reproduce this sheet for classroom use.

Name: _____ Date: _____

Symbols

Write the missing number.

0.10 , **0.20** , 0.30 , 0.40 , **0.50**

0.80 , **0.70** , 0.60 , 0.50 , **0.40**

0.30 , **0.40** , 0.50 , **0.60** , 0.70

0.80 , **0.70** , **0.60** , 0.50 , **0.40** , **0.30**

ANSWER KEY

Copyright © 2014 Symphony Learning LLC. Permission is granted to reproduce this sheet for classroom use.