Name: _____ Date: _____

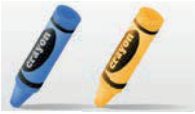

Manipulatives

Draw a dot to match the number.

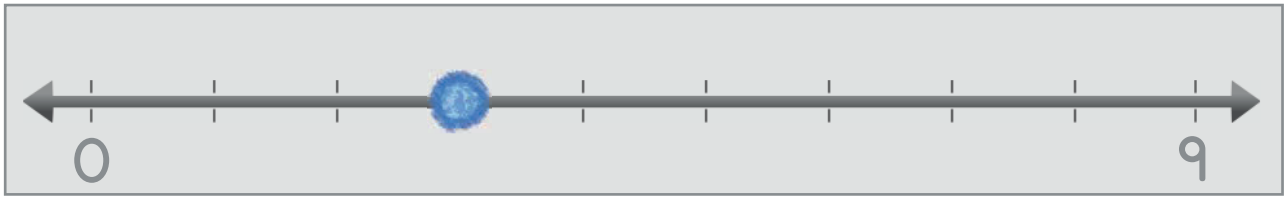

Example

3

1

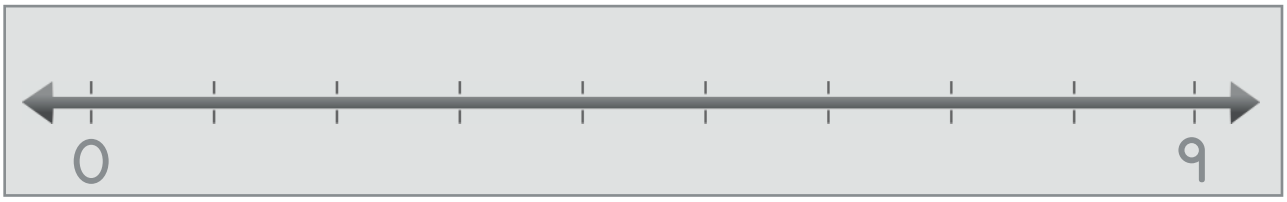

7

2

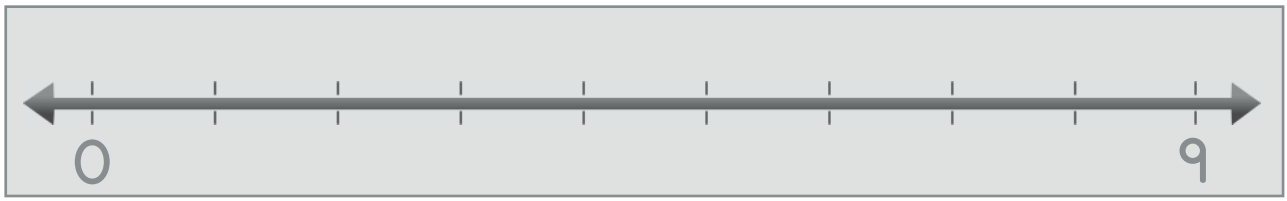

2

3

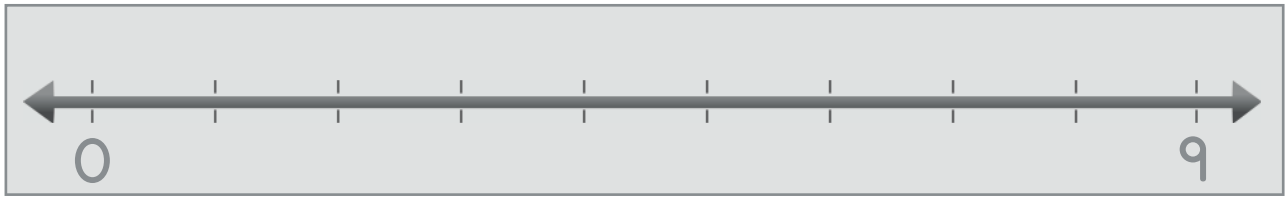

5

Copyright © 2019 Symphony Learning LLC. Permission is granted to reproduce this sheet for classroom use.

Name: _____ Date: _____

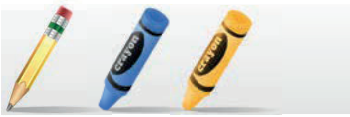

Manipulatives and Symbols

Draw a dot card to match the number.

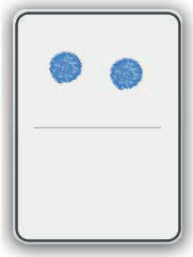

Example

2

1

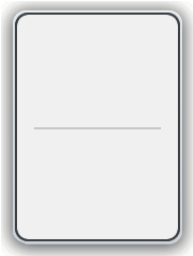

1

2

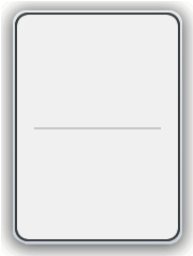

4

Copyright © 2019 Symphony Learning LLC. Permission is granted to reproduce this sheet for classroom use.

Name: _____ Date: _____

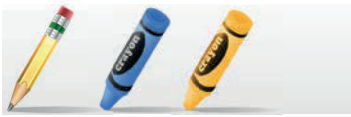

Manipulatives and Symbols

Draw a dot card to match the number.

1

3

2

6

3

7

4

5

Copyright © 2019 Symphony Learning LLC. Permission is granted to reproduce this sheet for classroom use.

Name: _____ Date: _____

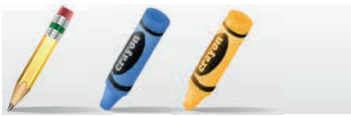

Manipulatives and Symbols

Write the number to match the dot card.

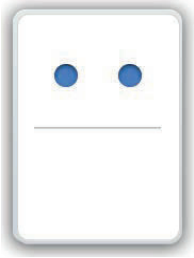

Example

2

1

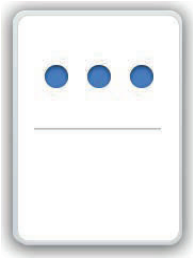

2

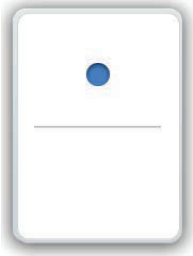

Copyright © 2019 Symphony Learning LLC. Permission is granted to reproduce this sheet for classroom use.

Name: _____ Date: _____

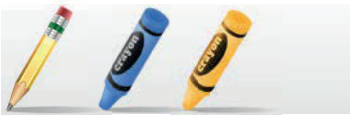

Manipulatives and Symbols

Write the number to match the dot card.

1

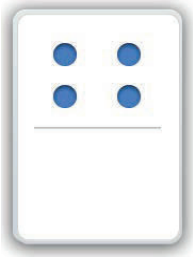

2

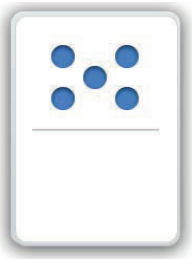

3

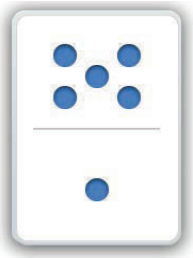

4

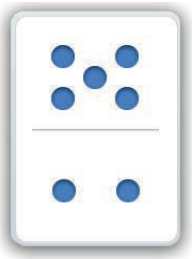

Copyright © 2019 Symphony Learning LLC. Permission is granted to reproduce this sheet for classroom use.

Name: _____ Date: _____

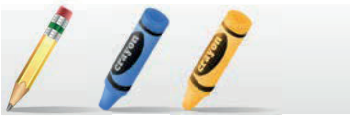

Manipulatives and Symbols

Write the missing number.

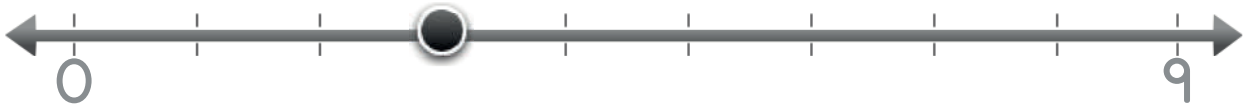

Example

3

1

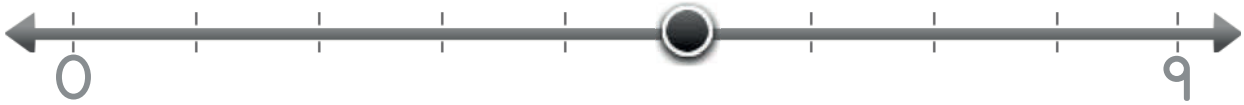

2

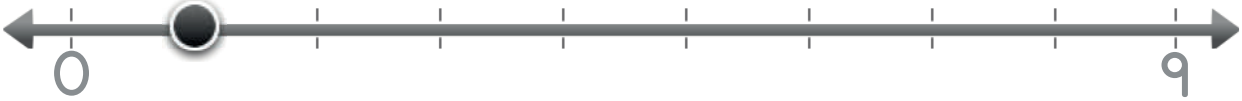

3

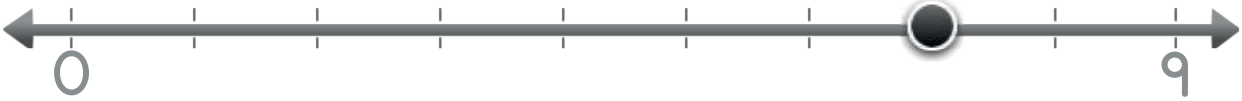

Copyright © 2019 Symphony Learning LLC. Permission is granted to reproduce this sheet for classroom use.

Draw a bar to match the number.

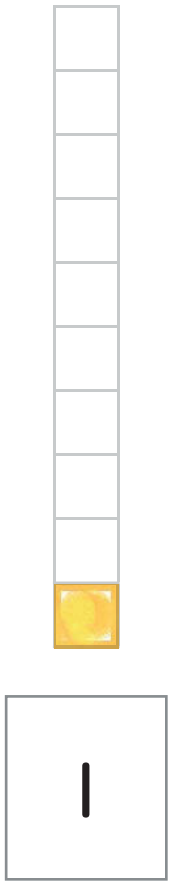

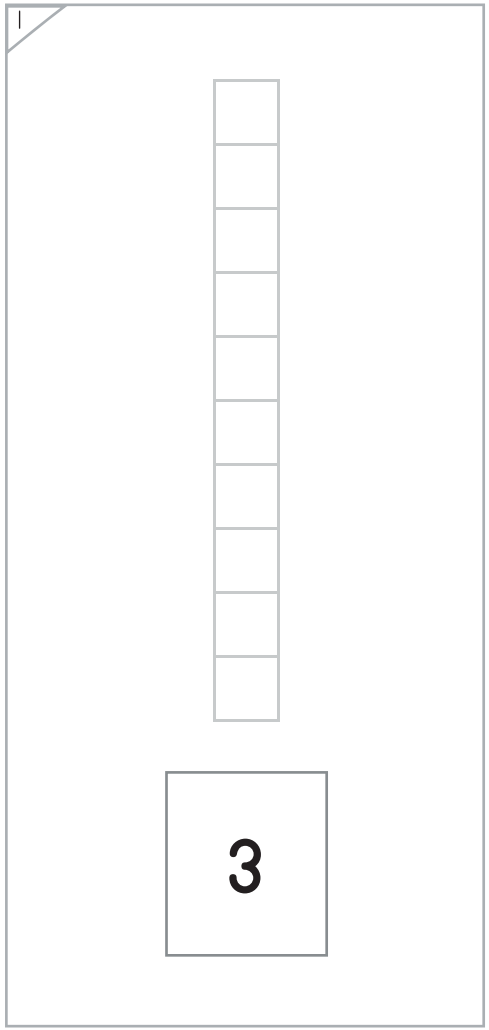

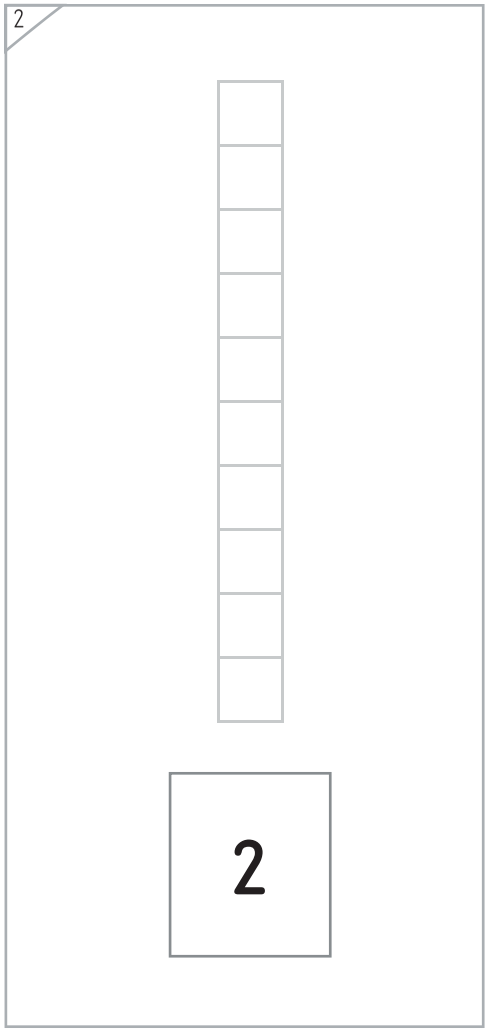

Example

Copyright © 2019 Symphony Learning LLC. Permission is granted to reproduce this sheet for classroom use.

Name: _____ Date: _____

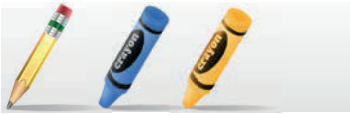

Manipulatives and Symbols

Draw a bar to match the number.

1

9

2

5

3

6

Copyright © 2019 Symphony Learning LLC. Permission is granted to reproduce this sheet for classroom use.

Name: _____ Date: _____

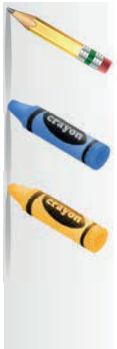

Manipulatives and Symbols

Write a number to match the bar.

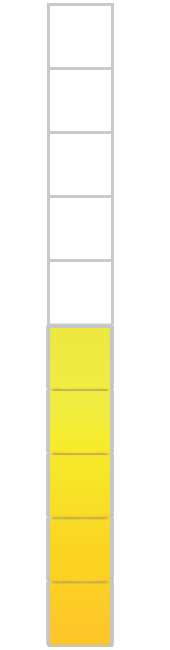

Example

5

1

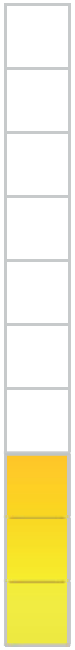

2

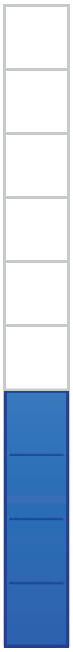

Copyright © 2019 Symphony Learning LLC. Permission is granted to reproduce this sheet for classroom use.

Name: _____ Date: _____

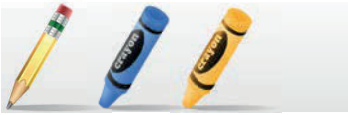

Manipulatives and Symbols

Write a number to match the bar.

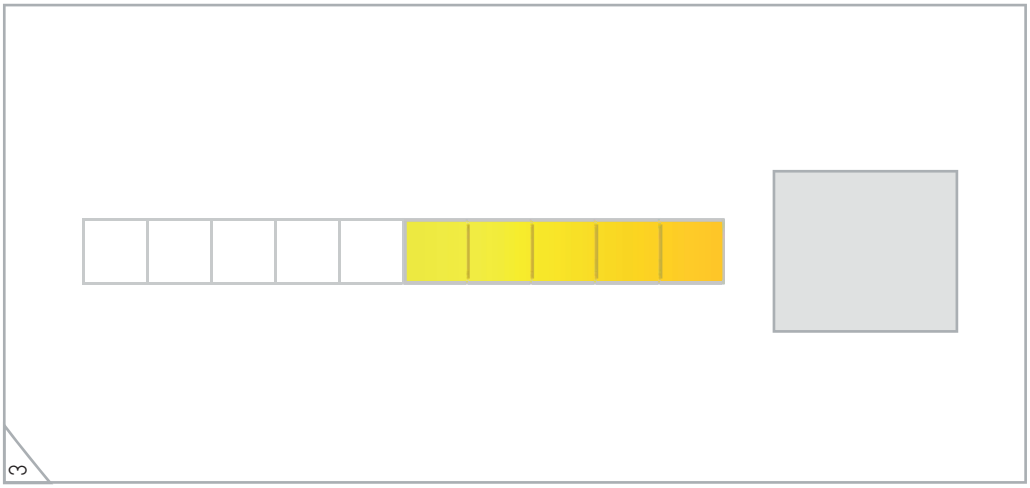

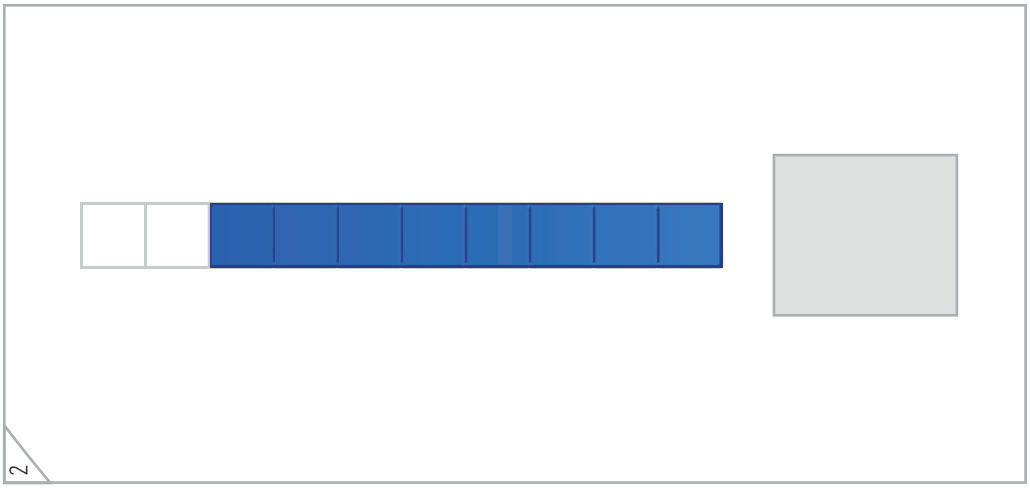

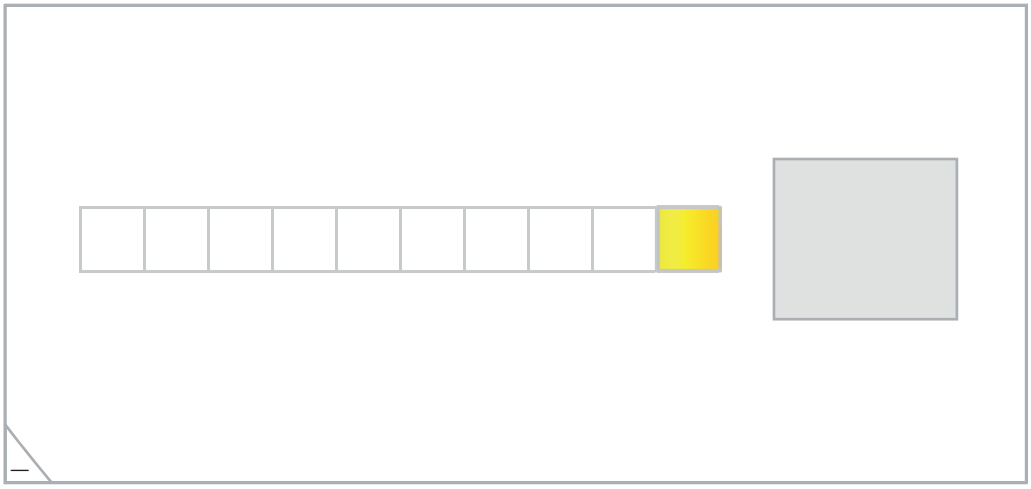

Copyright © 2019 Symphony Learning LLC. Permission is granted to reproduce this sheet for classroom use.