Name: _____ Date: _____

Manipulatives

# Draw the missing dot card to make 10.

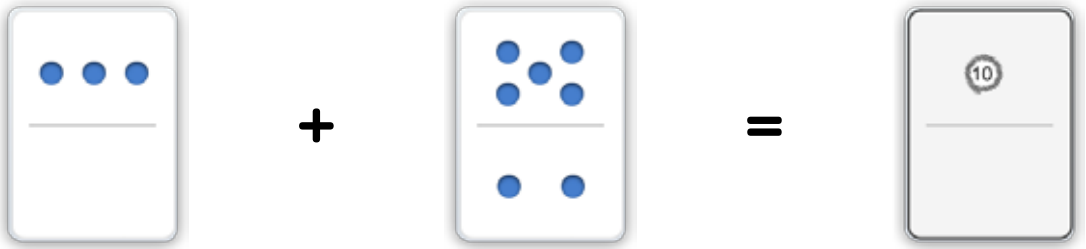

Example

ANSWER KEY

1

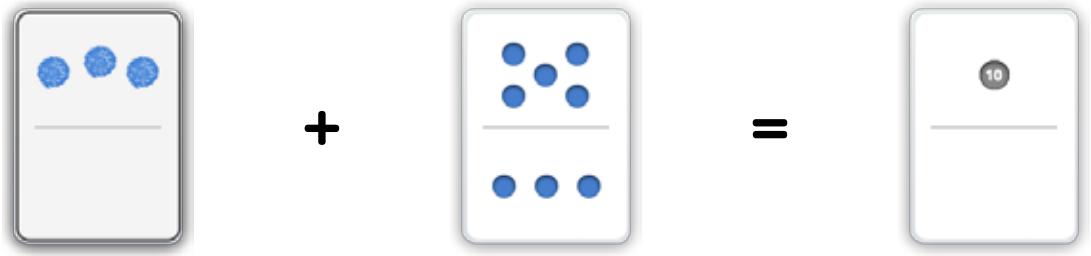


2

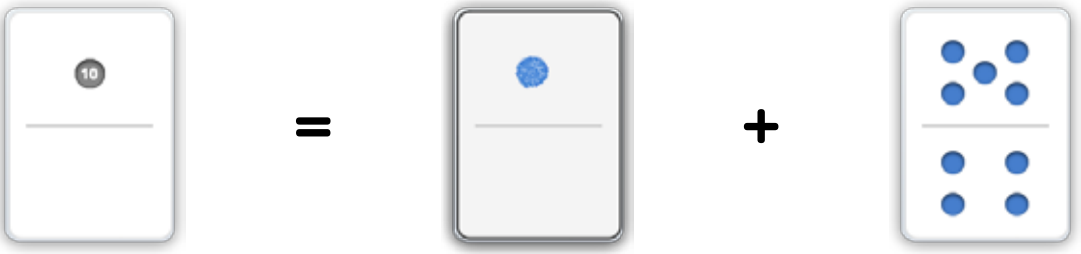


3

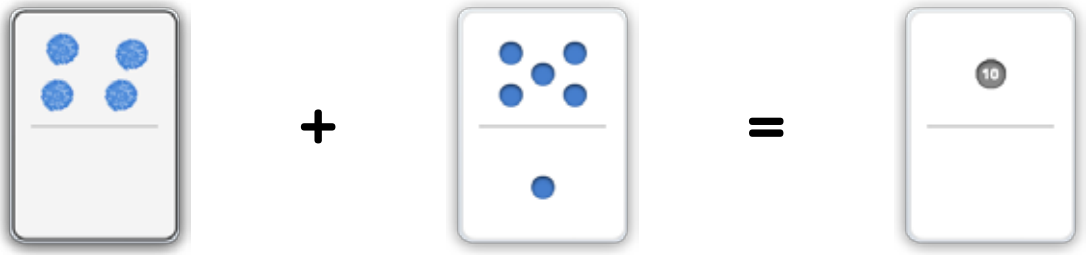


Copyright © 2014 Symphony Learning LLC. Permission is granted to reproduce this sheet for classroom use.

Name: _____ Date: _____

# Draw the missing numbers to show 10.

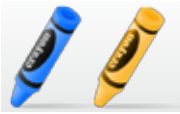

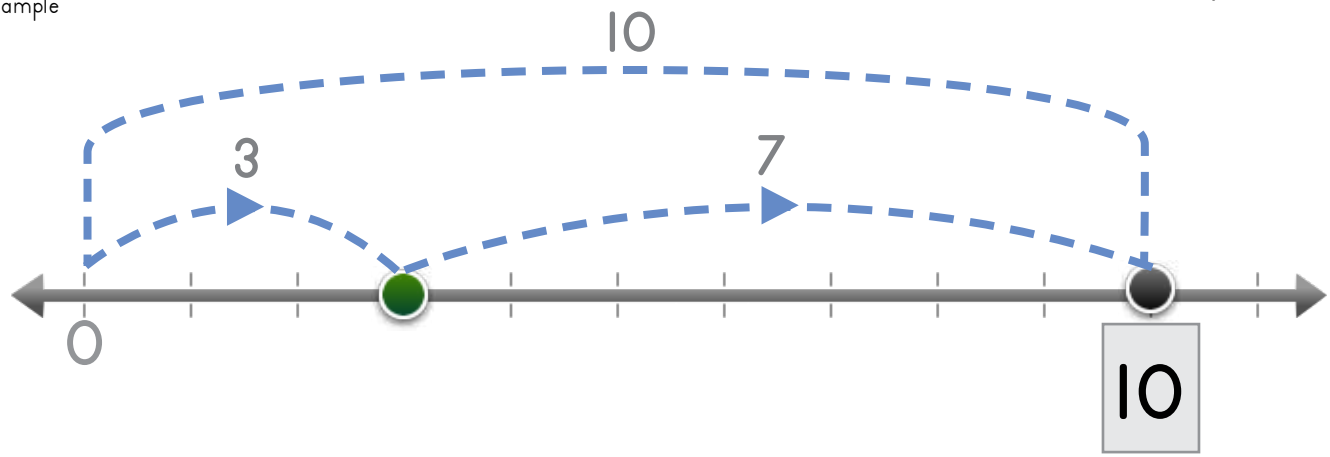

Manipulatives

Example

ANSWER KEY

1

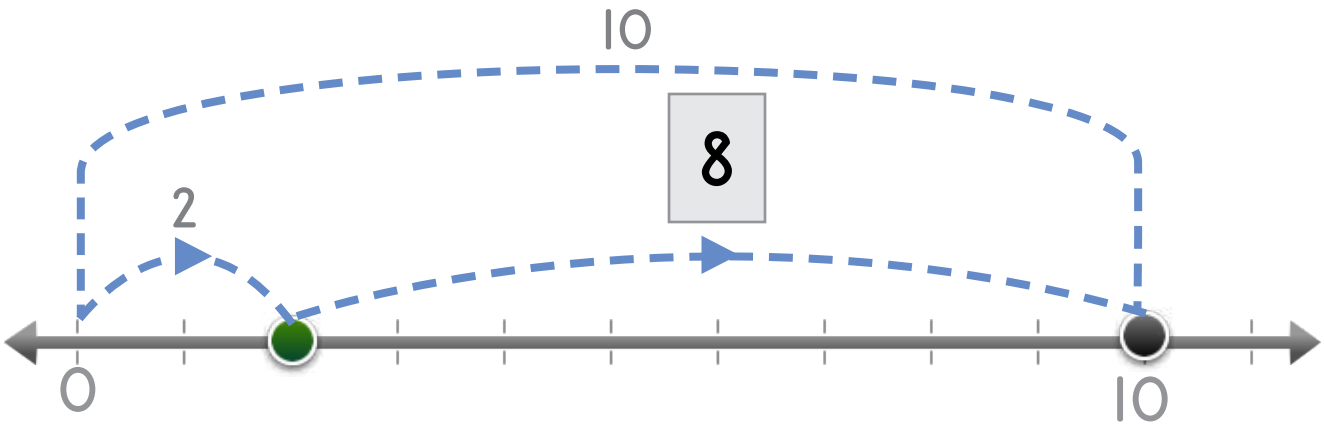


2

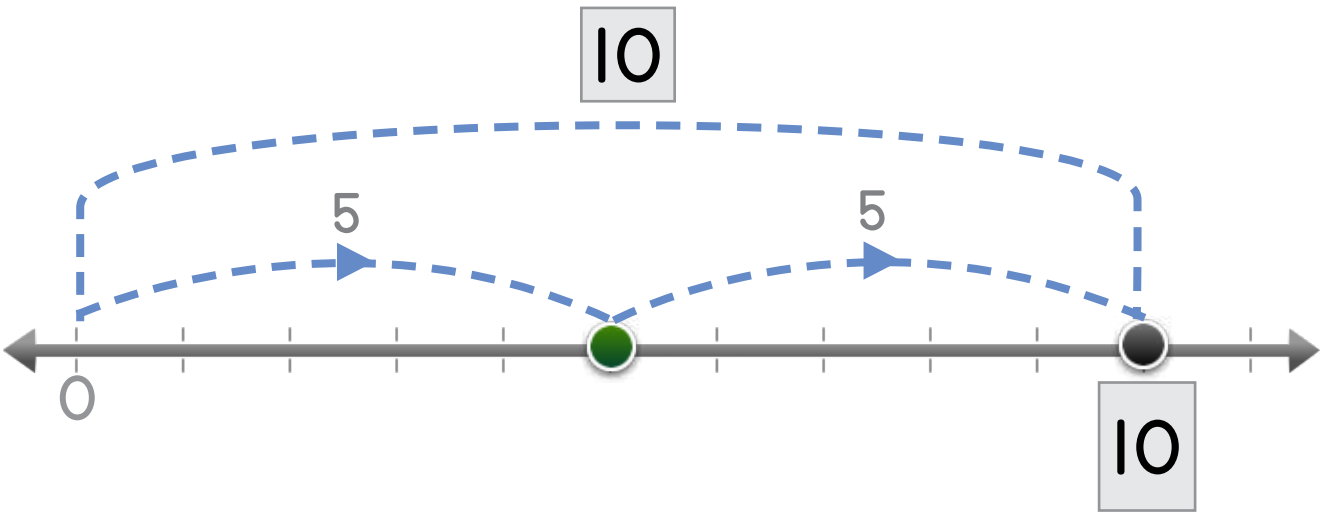


Copyright © 2014 Symphony Learning LLC. Permission is granted to reproduce this sheet for classroom use.

Name: _____ Date: _____

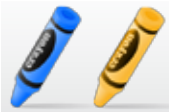

Manipulatives

# Draw the missing bar to make 10.

Example

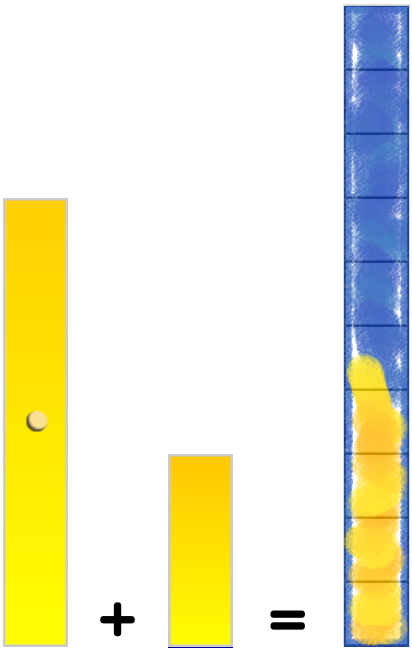

1

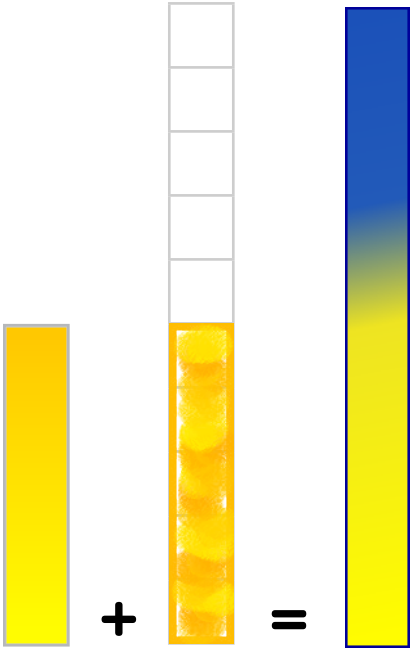

2

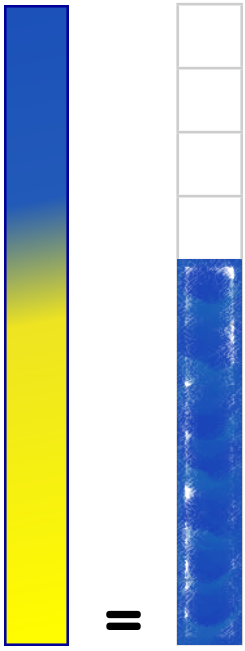

3

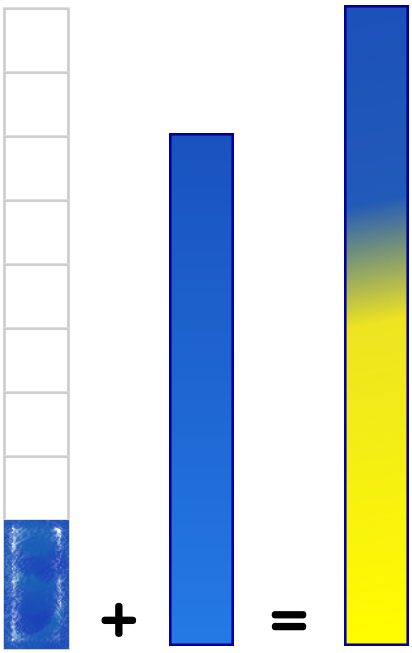

ANSWER KEY

Copyright © 2014 Symphony Learning LLC. Permission is granted to reproduce this sheet for classroom use.

Name: _____ Date: _____

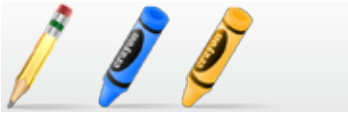

Manipulatives and Symbols

Draw dots and numbers to complete each number combination of 10.

ANSWER KEY

1

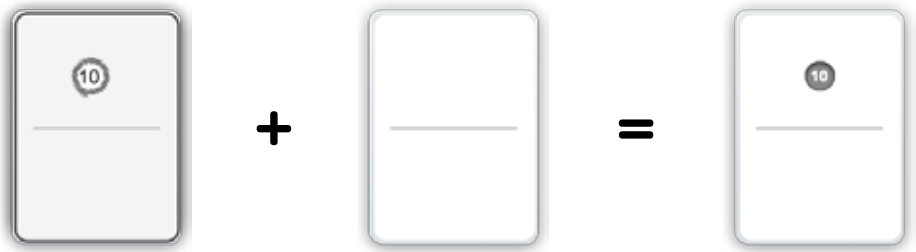


10 + 0 = 10

2

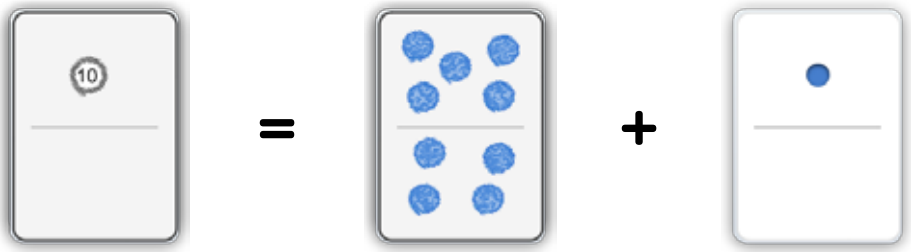


10 = 9 + 1

3

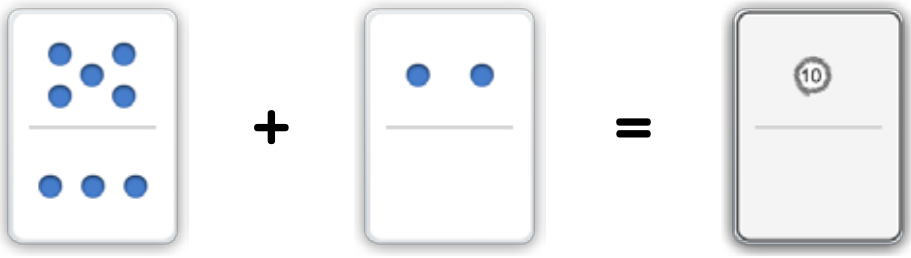


8 + 2 = 10

Copyright © 2014 Symphony Learning LLC. Permission is granted to reproduce this sheet for classroom use.

Name: _____ Date: _____

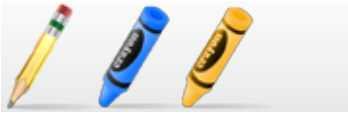

Manipulatives and Symbols

Draw the missing dots and numbers to make each total of 10.

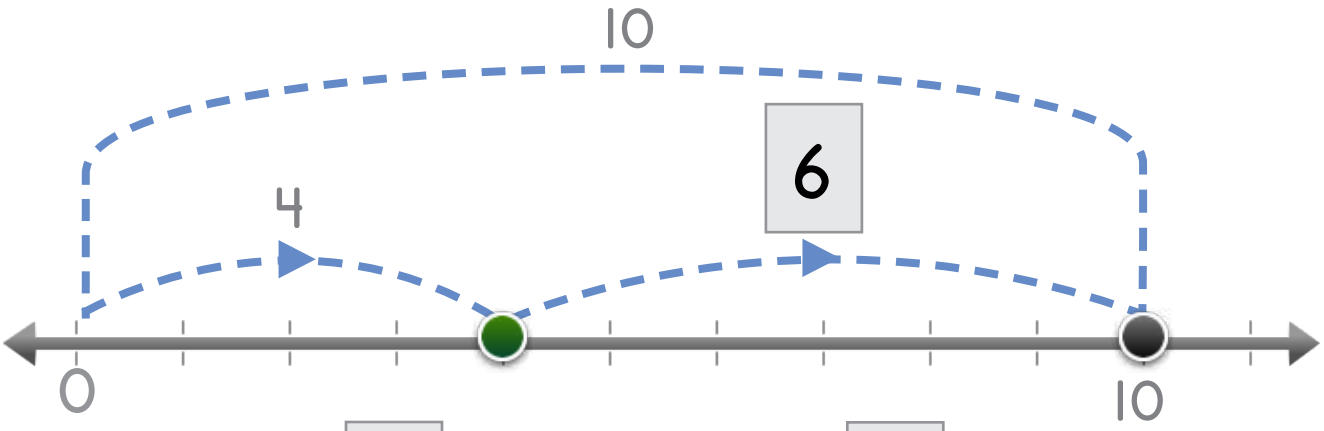

Example

4 + 6 = 10

ANSWER KEY

1

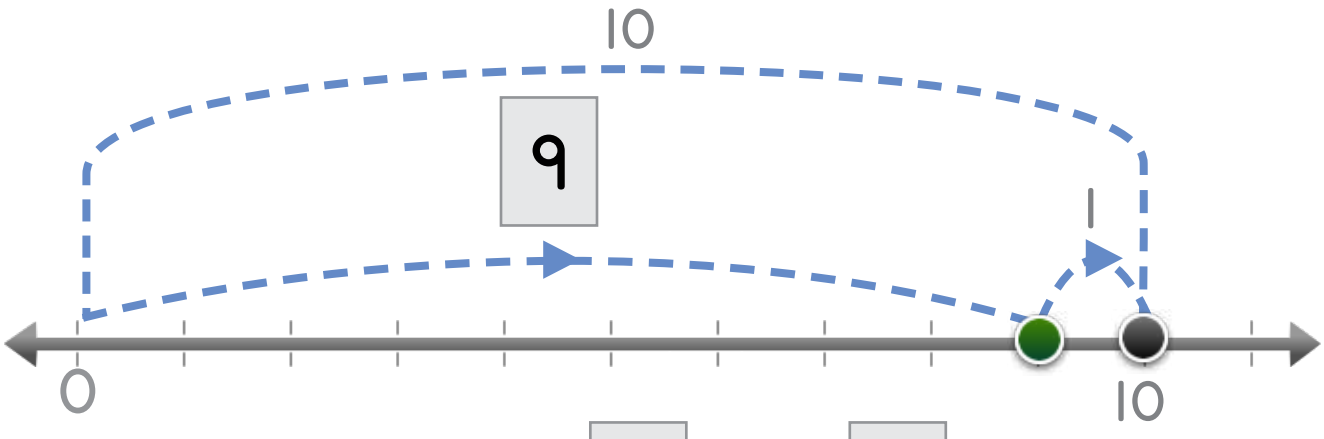


9 + 1 = 10

Copyright © 2014 Symphony Learning LLC. Permission is granted to reproduce this sheet for classroom use.

Name: _____ Date: _____

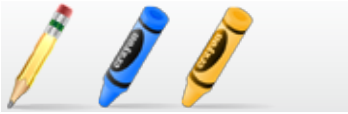

Manipulatives and Symbols

Draw the missing dots and numbers to complete each number fact.

1

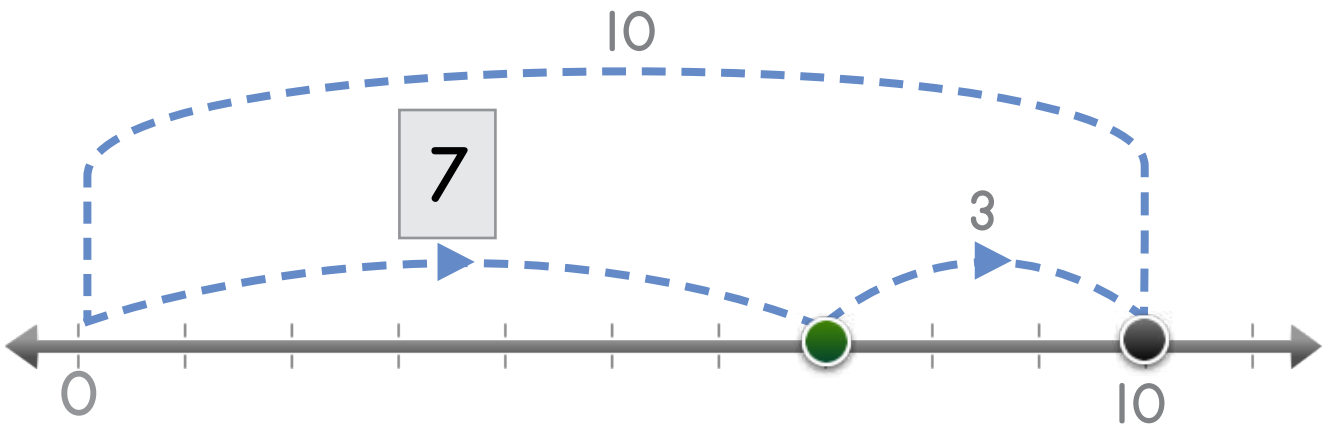


7 + 3 = 10

2

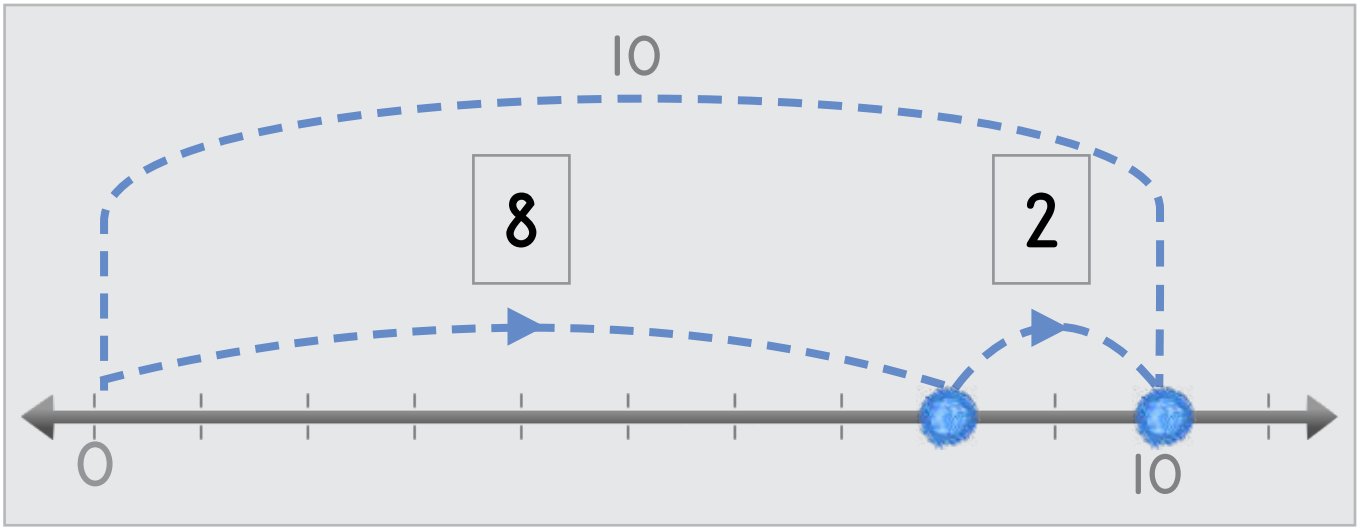


10 = 8 + 2

ANSWER KEY

Copyright © 2014 Symphony Learning LLC. Permission is granted to reproduce this sheet for classroom use.

Name: _____ Date: _____

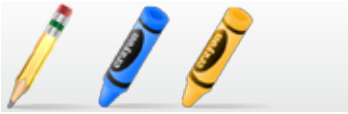

Manipulatives and Symbols

# Draw bars and numbers to complete each number fact.

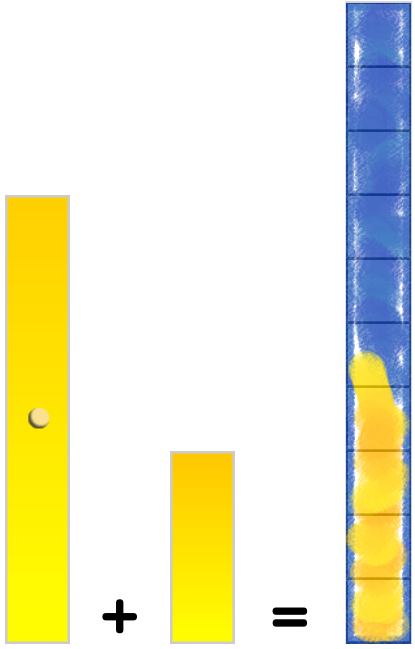

Example

7 + 3 = 10

1

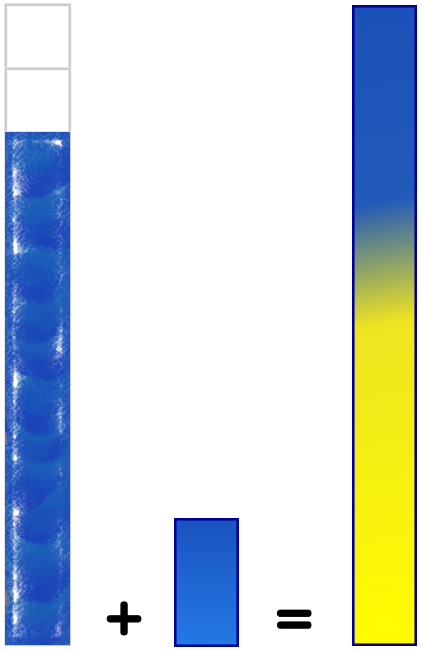

8 + 2 = 10

2

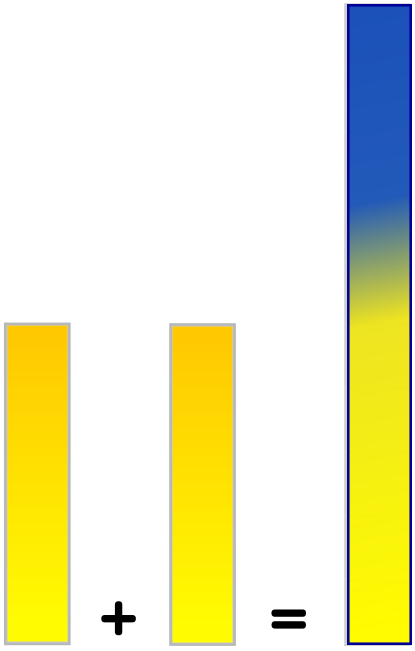

5 + 5 = 10

3

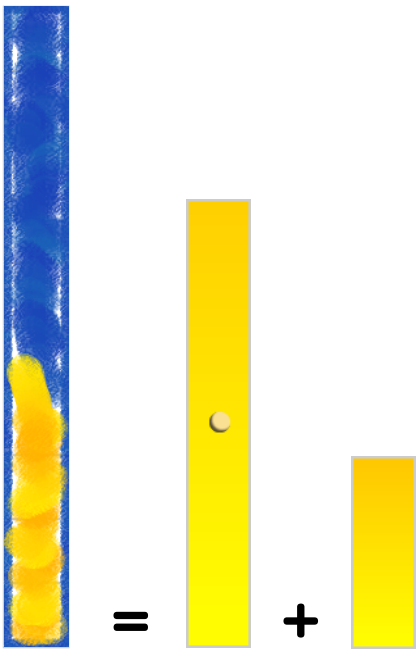

10 = 7 + 3

ANSWER KEY

Copyright © 2014 Symphony Learning LLC. Permission is granted to reproduce this sheet for classroom use.

Name: _____ Date: _____

Symbols

Complete each number fact of 10.

ANSWER KEY

| | |
|---|---|
| 1 + 9 = **10** | 10 + 0 = **10** |
| 10 = **7** + 3 | **10** = 5 + 5 |
| **3** + 7 = 10 | **6** + 4 = 10 |
| 0 + **10** = **10** | 3 + **7** = **10** |
| multiple correct solutions are possible | multiple correct solutions are possible |

Copyright © 2014 Symphony Learning LLC. Permission is granted to reproduce this sheet for classroom use.

Name: _____ Date: _____

Symbols

Complete each number fact of 10.

| | |
|---|---|
| 1 + 9 = **10** | 3 + 7 = **10** |
| **8** + 2 = 10 | **9** + 1 = 10 |
| **10** = 7 + 3 | 4 + 6 = **10** |
| 2 + **8** = 10 | 10 = **7** + 3 |
| **7** + 3 = 10 | **4** + 6 = 10 |
| **10** = 5 + 5 | 9 + **1** = 10 |
| 0 + **10** = **10** | 3 + **7** = **10** |

ANSWER KEY

multiple correct solutions are possible

multiple correct solutions are possible

Copyright © 2014 Symphony Learning LLC. Permission is granted to reproduce this sheet for classroom use.

Name: _____ Date: _____

Symbols

Complete each number fact of 10.

ANSWER KEY

| | |
|---|---|
| 8 + 2 = **10** | **10** = 3 + 7 |
| **4** + 6 = 10 | **1** + 9 = 10 |
| 3 + 7 = **10** | 0 + 10 = **10** |
| 8 + **2** = 10 | 10 = **3** + 7 |
| 10 = **9** + 1 | **6** + 4 = 10 |
| 5 + 5 = **10** | 9 + **1** = 10 |
| 0 + **10** = **10** | 1 + **9** = **10** |

multiple correct solutions are possible

multiple correct solutions are possible

Copyright © 2014 Symphony Learning LLC. Permission is granted to reproduce this sheet for classroom use.