Name: _____ Date: _____

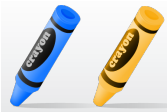

Manipulatives

Draw a dot card that is LESS THAN.

Example

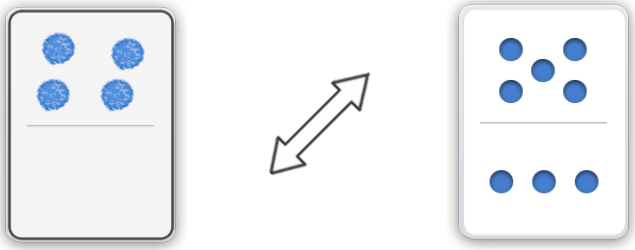

1

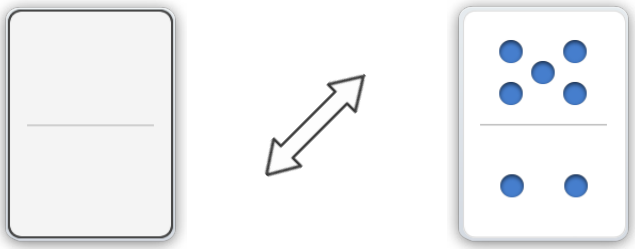

2

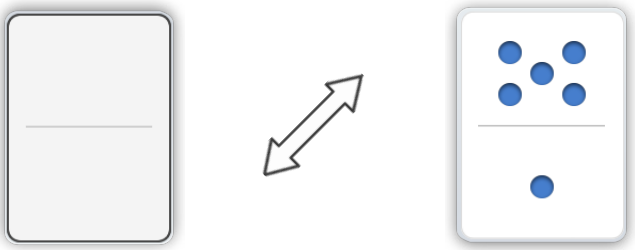

3

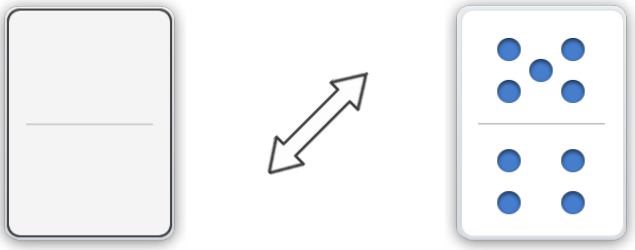

Copyright © 2014 Symphony Learning LLC. Permission is granted to reproduce this sheet for classroom use.

Name: _____ Date: _____

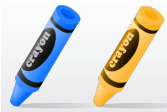

Manipulatives

Draw dot cards that are LESS THAN.

Example

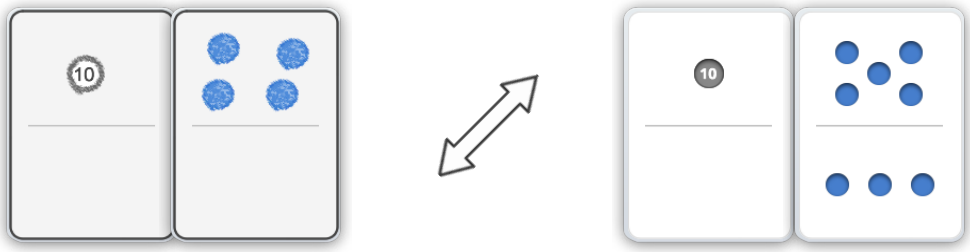

1

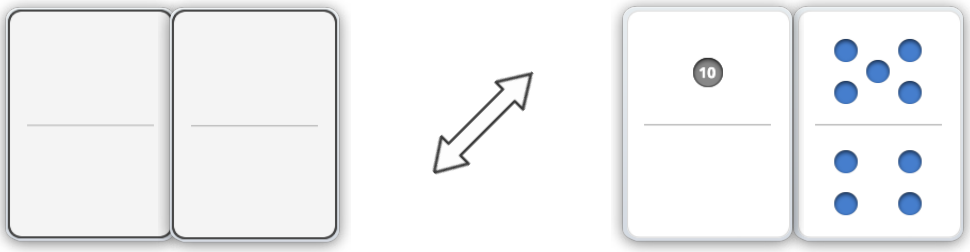

2

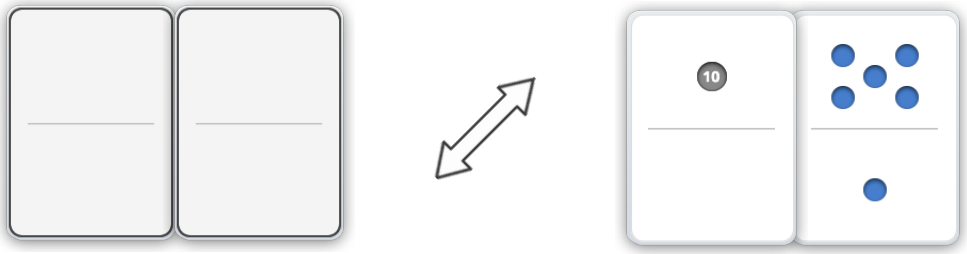

3

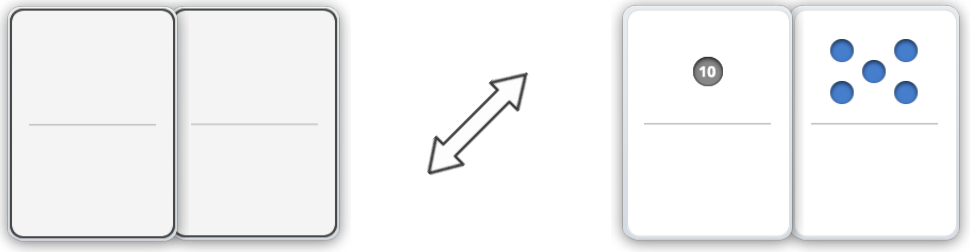

Copyright © 2014 Symphony Learning LLC. Permission is granted to reproduce this sheet for classroom use.

Name: _____ Date: _____

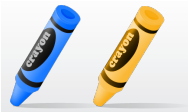

Manipulatives

Draw a dot on the number line that is LESS THAN.

Example

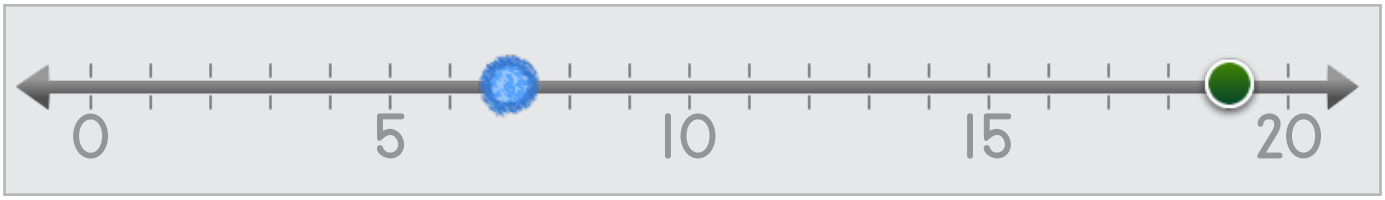

1

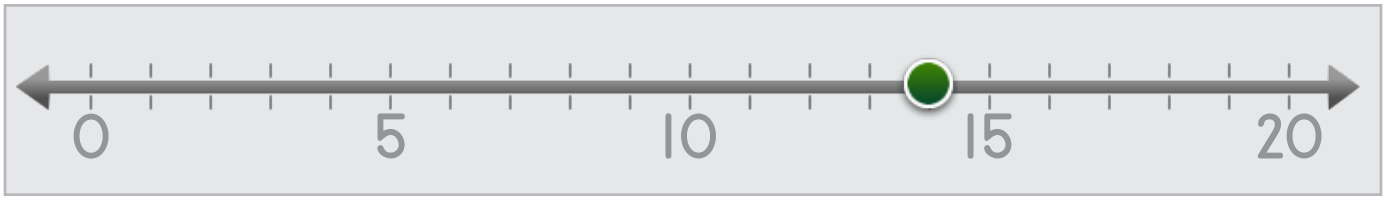

2

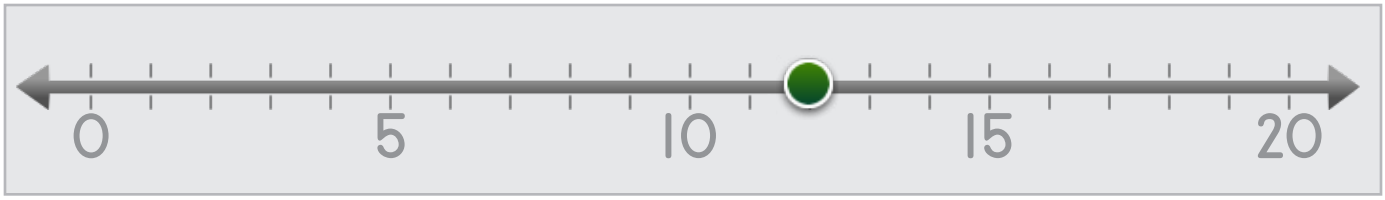

3

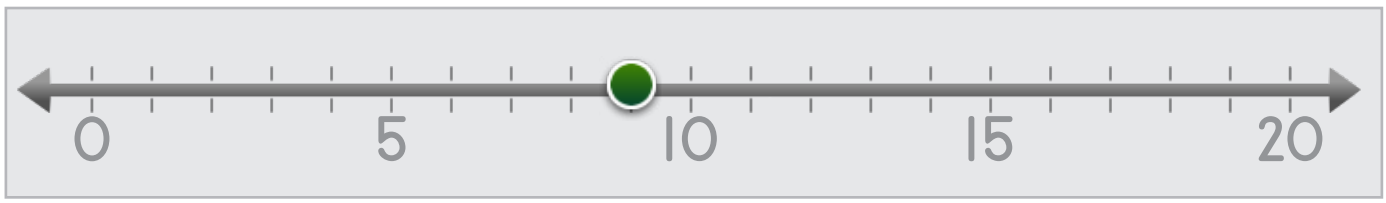

Copyright © 2014 Symphony Learning LLC. Permission is granted to reproduce this sheet for classroom use.

Name: _____ Date: _____

Draw a bar that is LESS THAN.

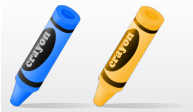

Manipulatives

Example

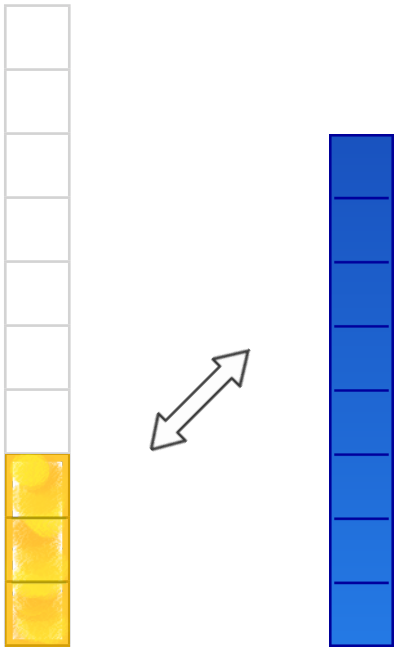

1

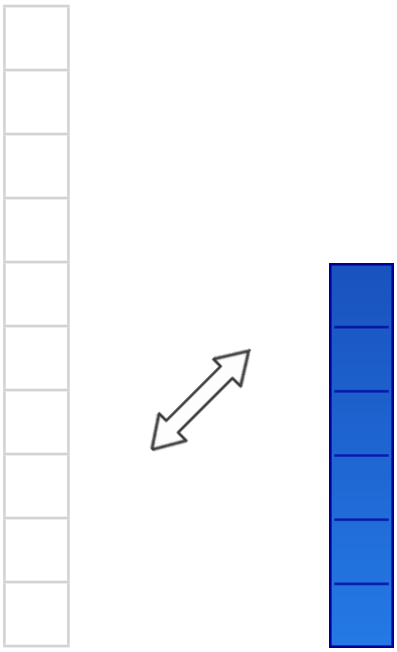

2

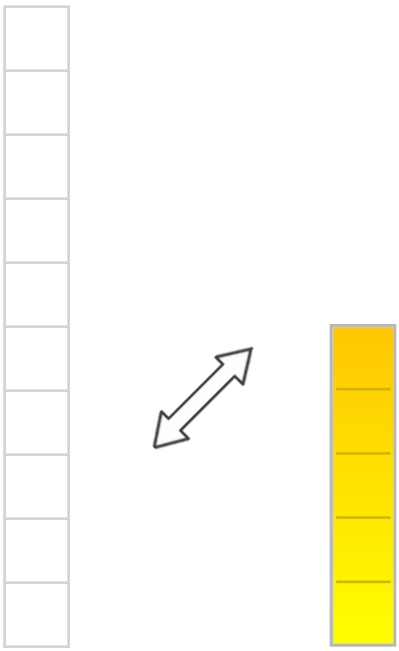

3

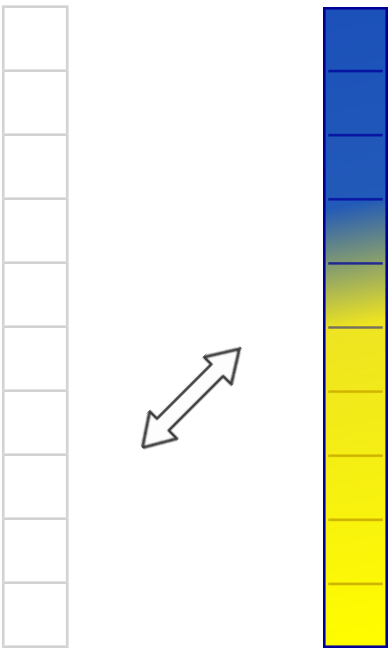

Copyright © 2014 Symphony Learning LLC. Permission is granted to reproduce this sheet for classroom use.

Name: _____ Date: _____

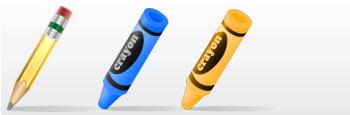

Manipulatives and Symbols

Draw numbers and dot cards to match.

1

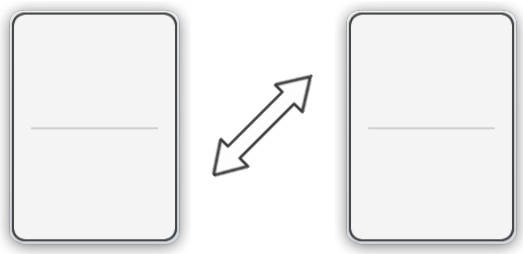

3 < 7

2

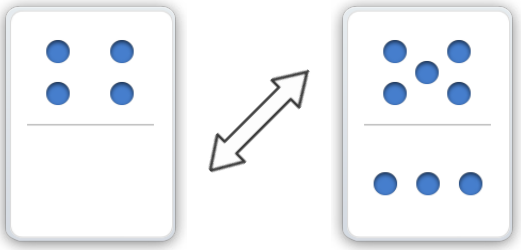

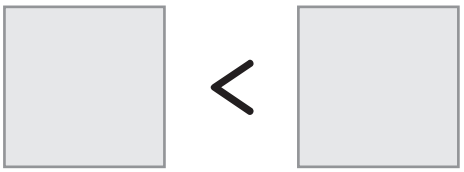

3

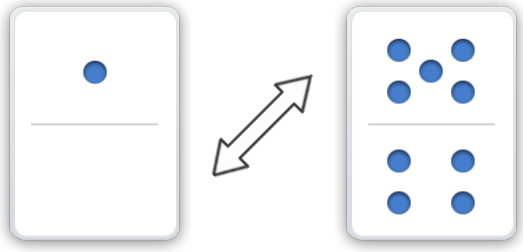

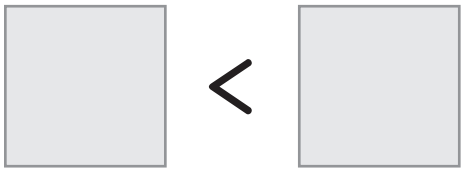

4

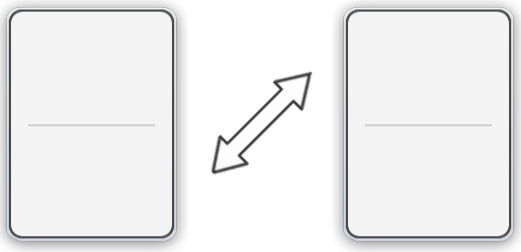

2 < 5

Copyright © 2014 Symphony Learning LLC. Permission is granted to reproduce this sheet for classroom use.

Name: _____ Date: _____

Draw numbers and dot cards to match.

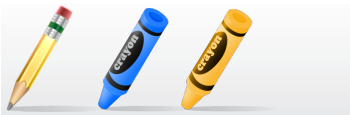

Manipulatives and Symbols

1

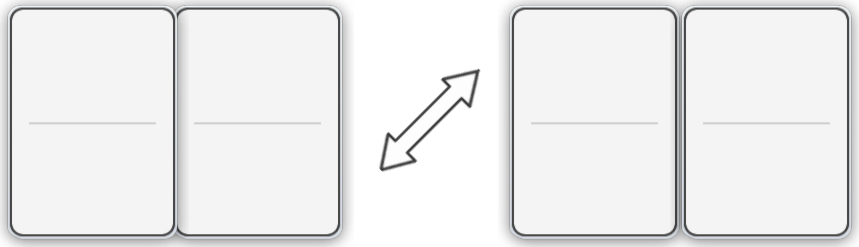

13 < 17

2

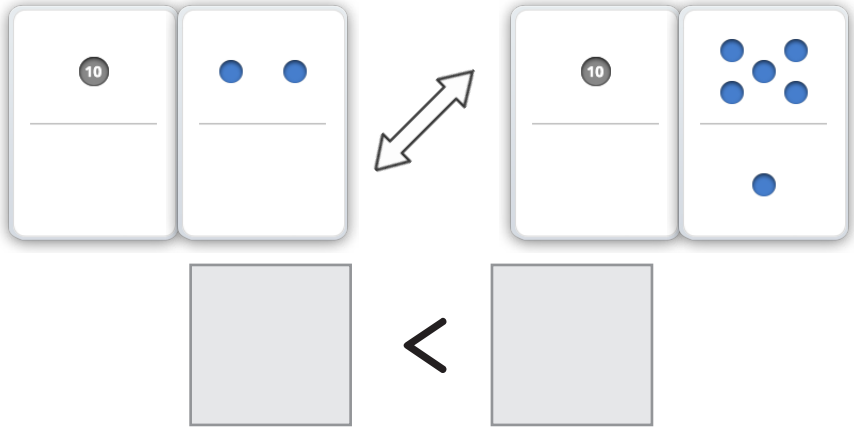

<

3

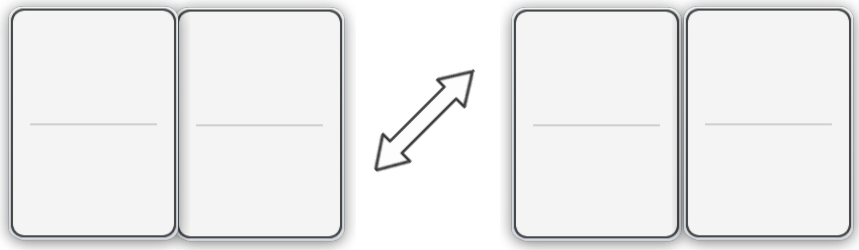

11 < 19

Copyright © 2014 Symphony Learning LLC. Permission is granted to reproduce this sheet for classroom use.

Name: _____ Date: _____

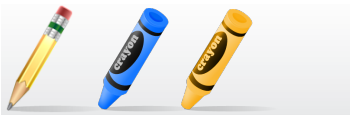

Draw numbers and dots on the number line to match.

Manipulatives and Symbols

1

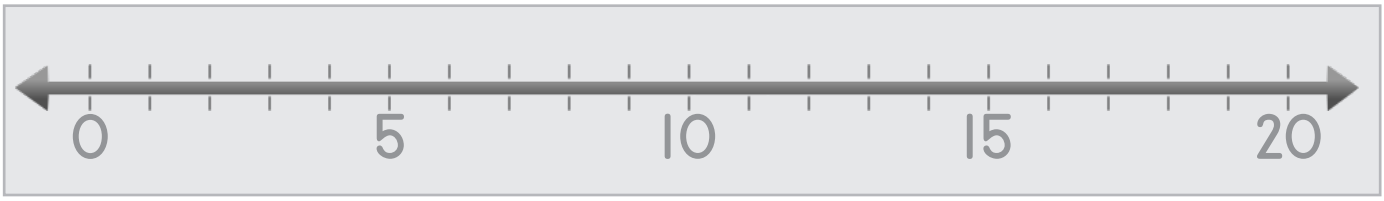

6 < 14

2

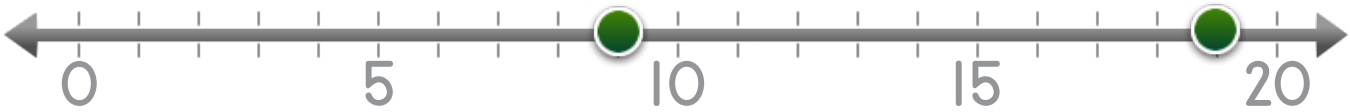

_____ < _____

3

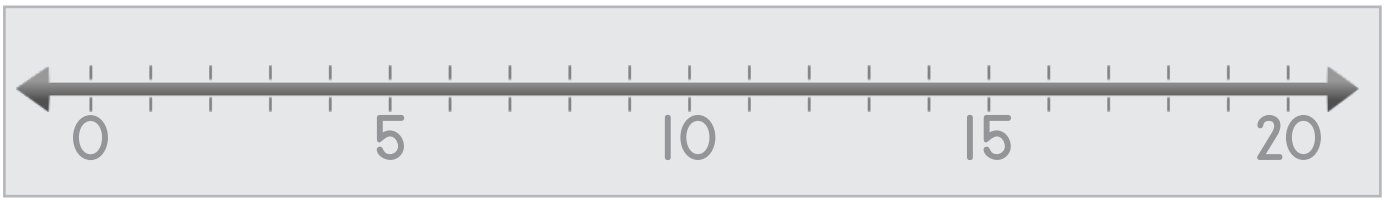

8 < 18

Copyright © 2014 Symphony Learning LLC. Permission is granted to reproduce this sheet for classroom use.

Name: _____ Date: _____

Draw bars and numbers to match.

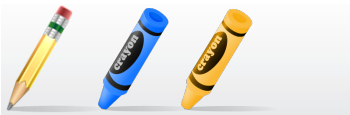

Manipulatives and Symbols

1

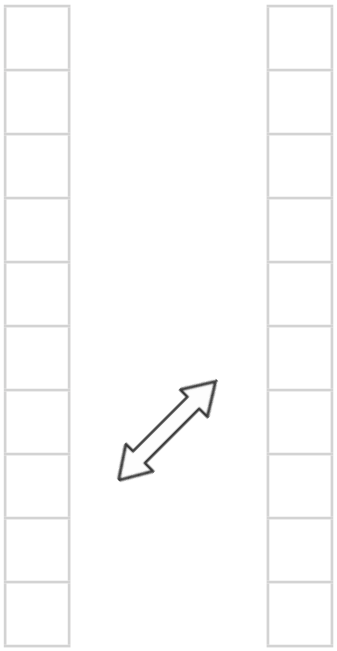

2 < 8

2

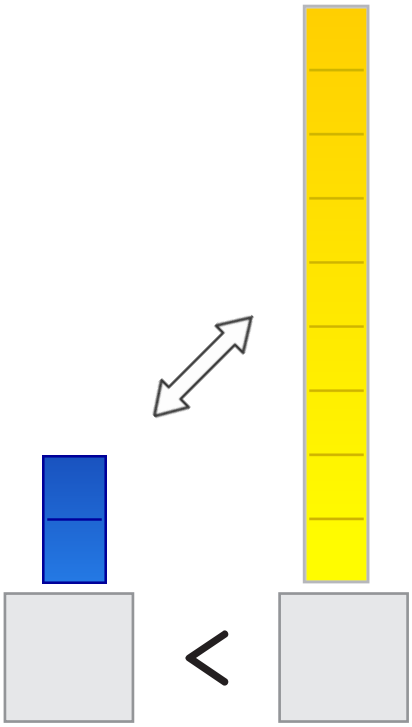

<

3

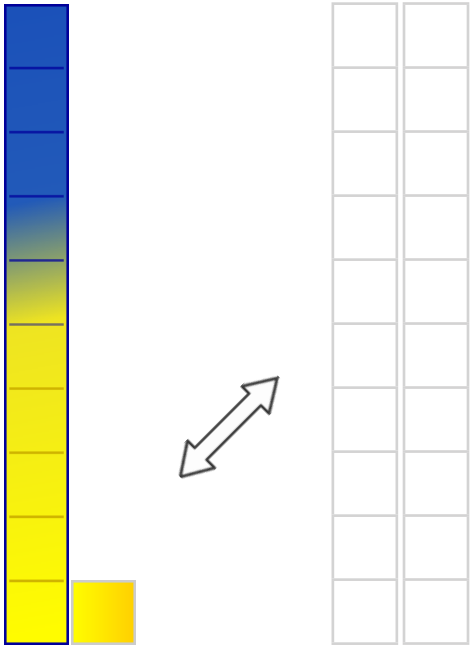

<

4

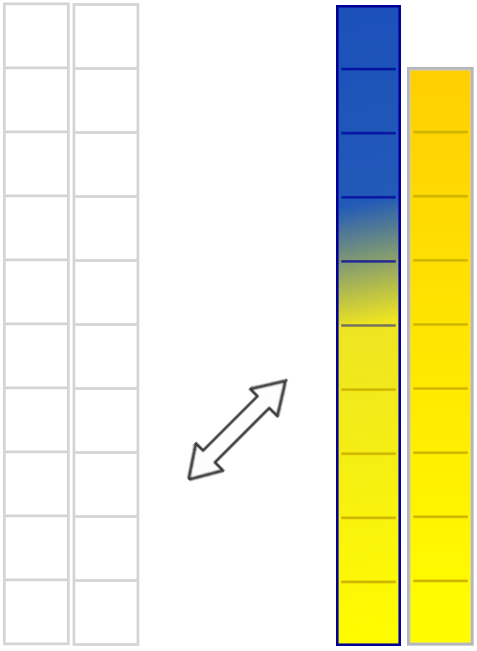

12 <

Copyright © 2014 Symphony Learning LLC. Permission is granted to reproduce this sheet for classroom use.

Name: _____ Date: _____

Symbols

Fill in the boxes to make each number comparison true.

0 ☐ 3	1 < ☐
☐ < 6	4 ☐ 7
5 = ☐	☐ > 9
3 < ☐	☐ = 1
☐ > 7	4 ☐ 4
1 ☐ 2	8 < ☐
3 ☐ ☐	☐ ☐ 5

Copyright © 2014 Symphony Learning LLC. Permission is granted to reproduce this sheet for classroom use.

Name: _____ Date: _____

Symbols

Fill in the boxes to make each number comparison true.

10 ☐ 13	11 > ☐
☐ < 16	14 ☐ 17
15 = ☐	☐ < 13
11 > ☐	☐ = 10
☐ < 17	14 ☐ 19
12 ☐ 12	13 < ☐
13 ☐ ☐	☐ ☐ 15

Copyright © 2014 Symphony Learning LLC. Permission is granted to reproduce this sheet for classroom use.

Name: _____ Date: _____

Word Problems

Read the story.

Rasheed has a pet bird that weighs 3 pounds.
Faith has a pet bird that weighs 2 pounds.

Draw dot cards to make a model for the story.

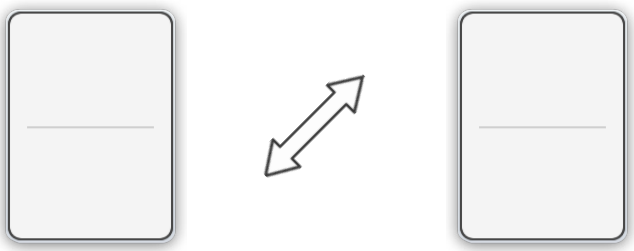

Write a number comparison that matches your model.

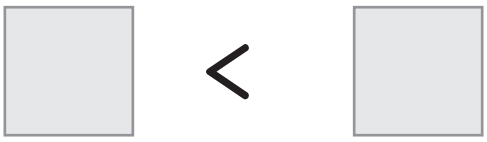

Copyright © 2014 Symphony Learning LLC. Permission is granted to reproduce this sheet for classroom use.

Name: _____ Date: _____

Word Problems

Read the story.

Rasheed collects 13 coins for his collection.
Faith collects 12 coins.

Draw dot cards to make a model for the story.

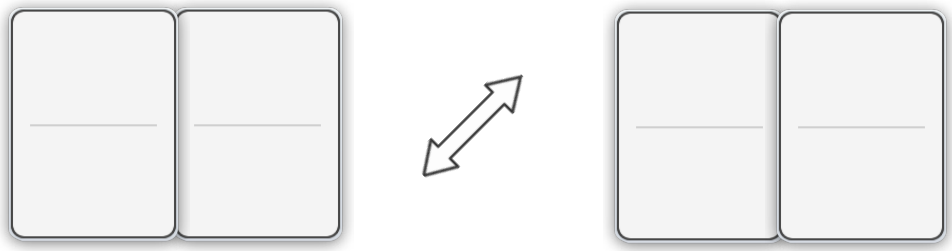

Write a number comparison that matches your model.

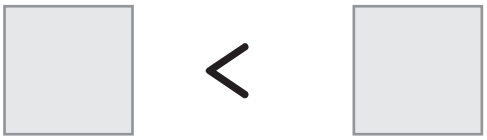

Copyright © 2014 Symphony Learning LLC. Permission is granted to reproduce this sheet for classroom use.

Name: _____ Date: _____

Word Problems

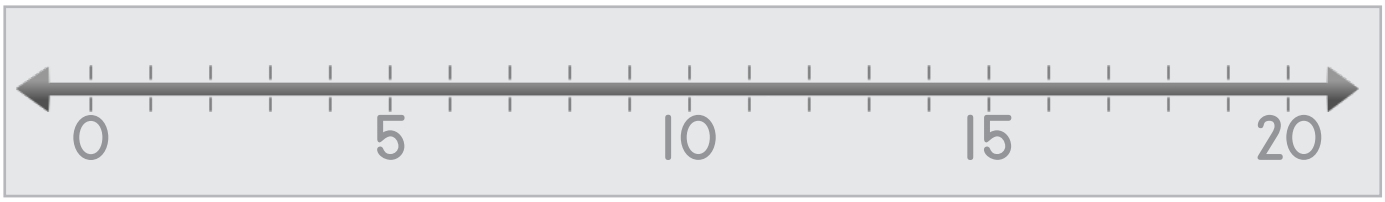

Read the story.

During the weekend, Sue walked 2 miles around her town, and Daria walked 5 miles.

Draw dots on the number line to make a model for the story.

Write a number comparison that matches your model.

Copyright © 2014 Symphony Learning LLC. Permission is granted to reproduce this sheet for classroom use.

Name: _____ Date: _____

Word Problems

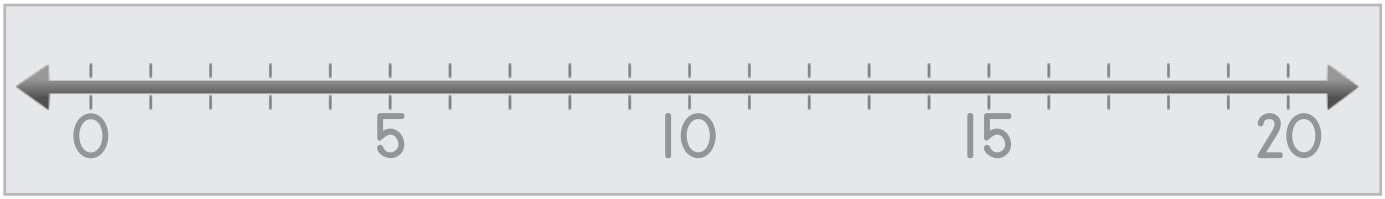

Read the story.

Tyler drank 12 bottles of water during the week.
Darrell drank 15 bottles of water during the week.

Draw dots on the number line to make a model for the story.

Write a number comparison that matches your model.

Copyright © 2014 Symphony Learning LLC. Permission is granted to reproduce this sheet for classroom use.