Name: _____ Date: _____

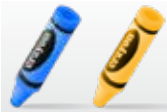

Manipulatives

Draw a dot card to make each comparison true.

Example

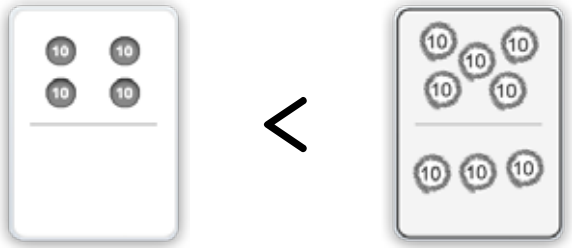

1

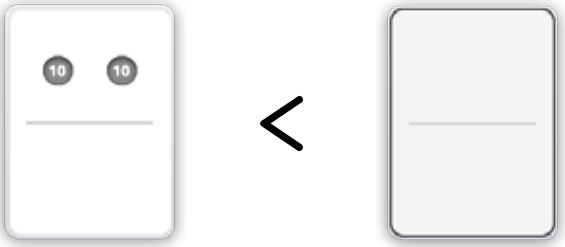

2

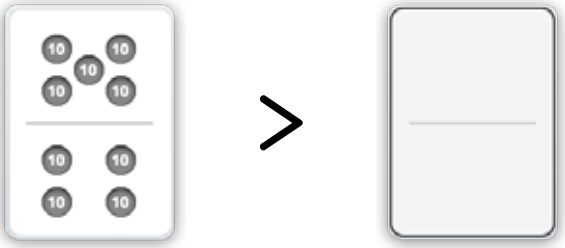

3

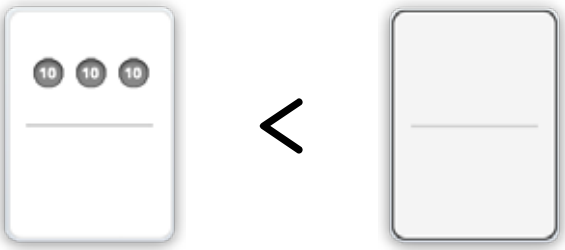

Copyright © 2014 Symphony Learning LLC. Permission is granted to reproduce this sheet for classroom use.

Name: _____ Date: _____

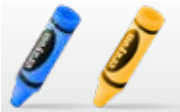

Manipulatives

Draw a dot on the number line that is more.

Example

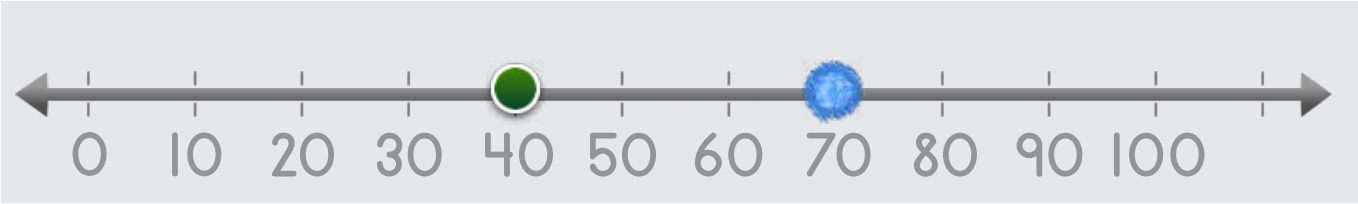

1

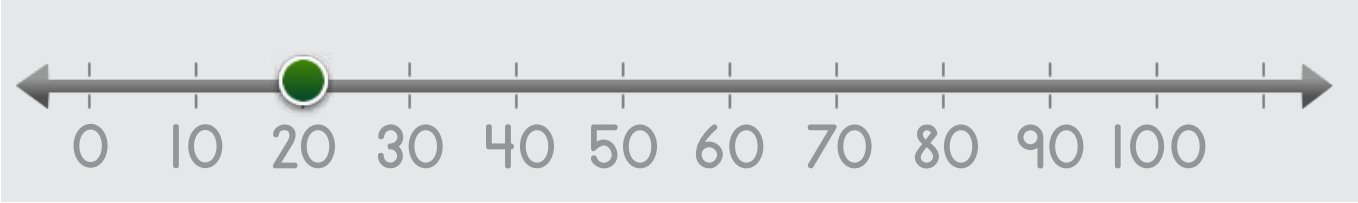

2

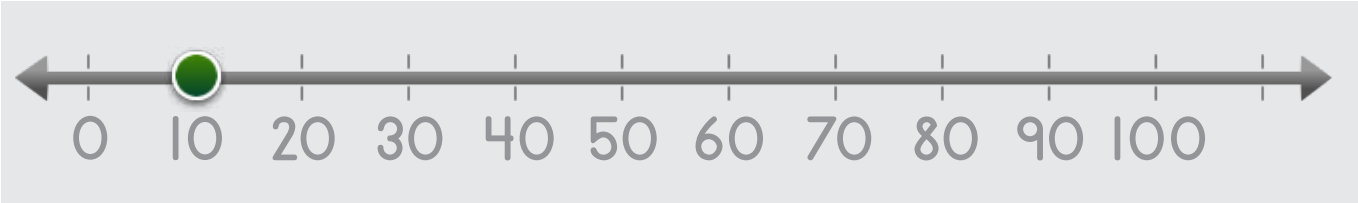

3

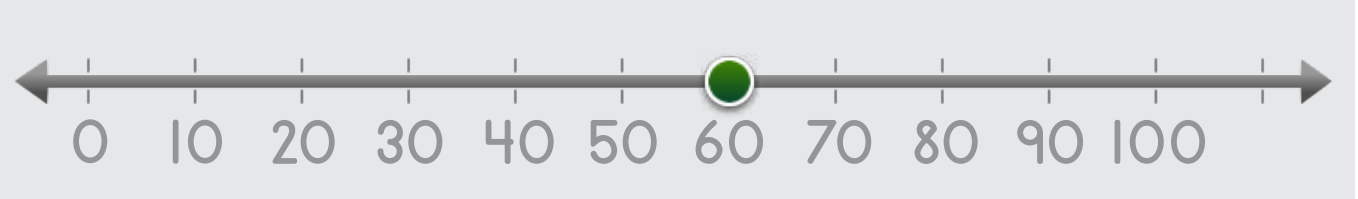

Copyright © 2014 Symphony Learning LLC. Permission is granted to reproduce this sheet for classroom use.

Name: _____ Date: _____

Manipulatives

Draw bars to make each comparison true.

Example

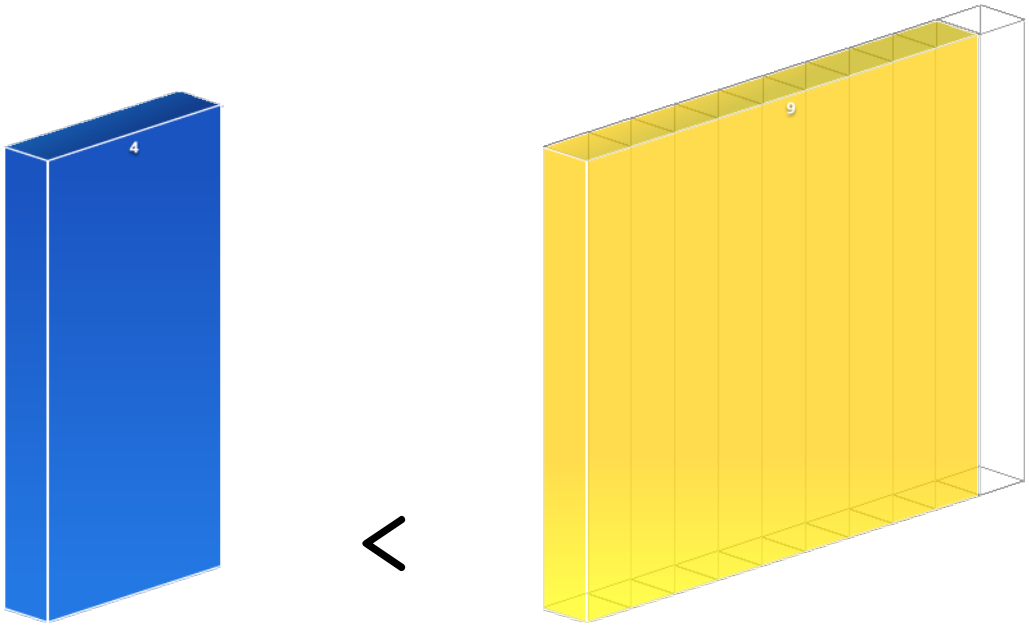

1

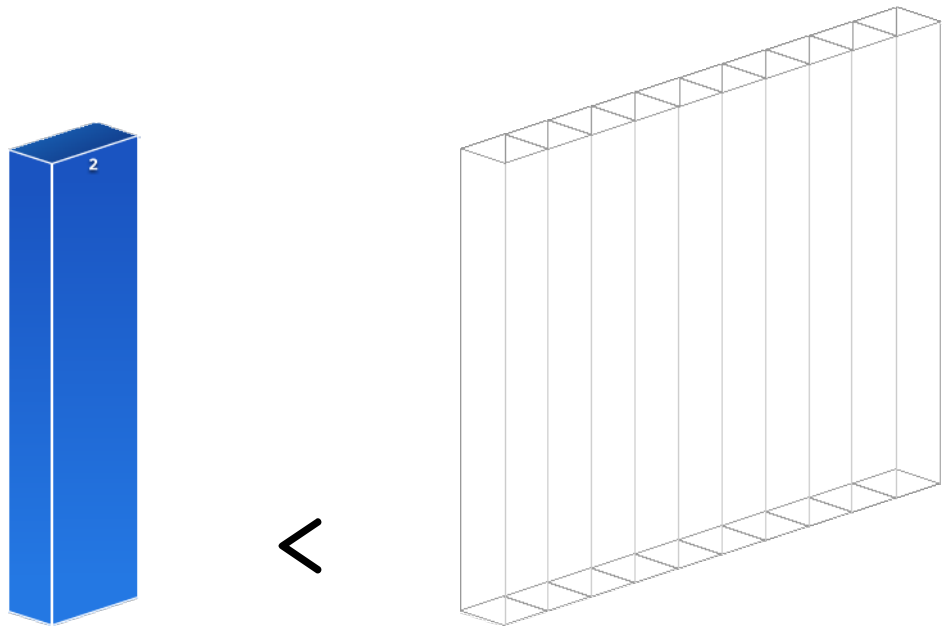

Copyright © 2014 Symphony Learning LLC. Permission is granted to reproduce this sheet for classroom use.

Name: _____ Date: _____

Draw dot cards and numbers to match.

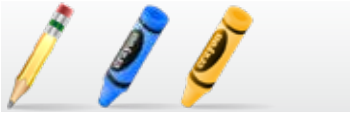

Manipulatives and Symbols

1

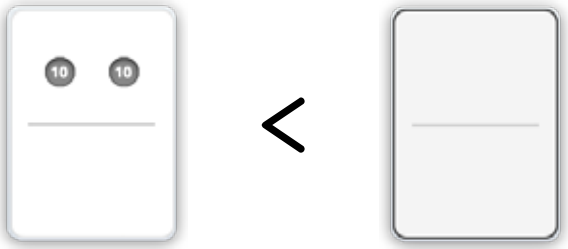

< 60

2

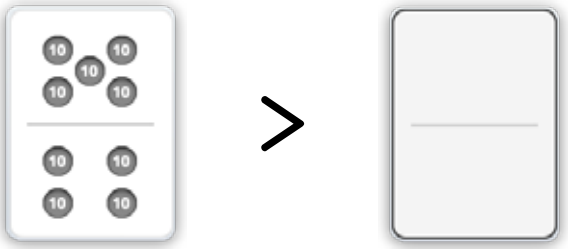

90 >

3

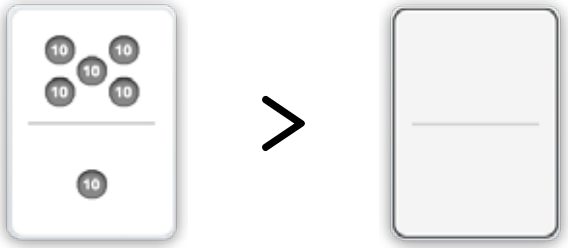

>

4

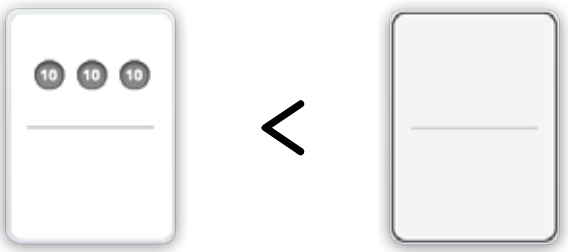

< 50

Copyright © 2014 Symphony Learning LLC. Permission is granted to reproduce this sheet for classroom use.

Name: _____ Date: _____

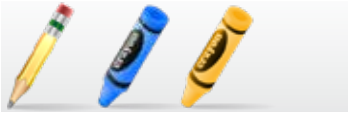

Draw a dot and number to match.

Manipulatives and Symbols

1

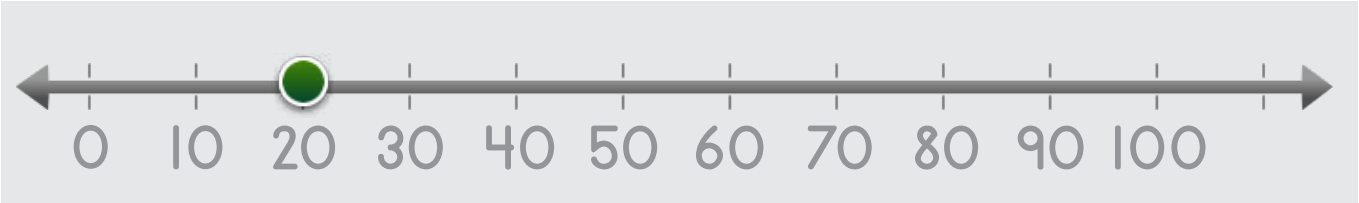

☐ < 90

2

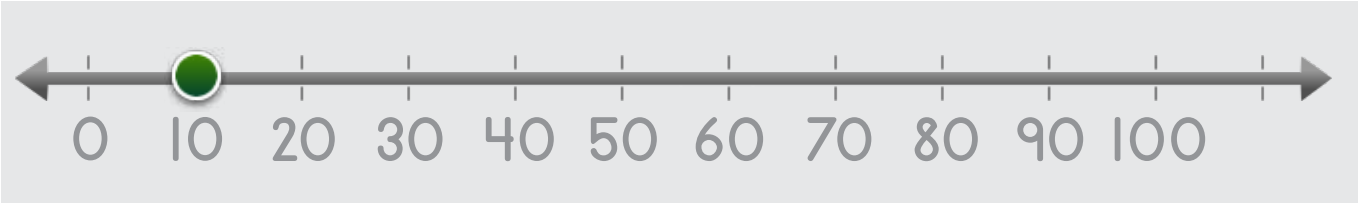

10 < ☐

3

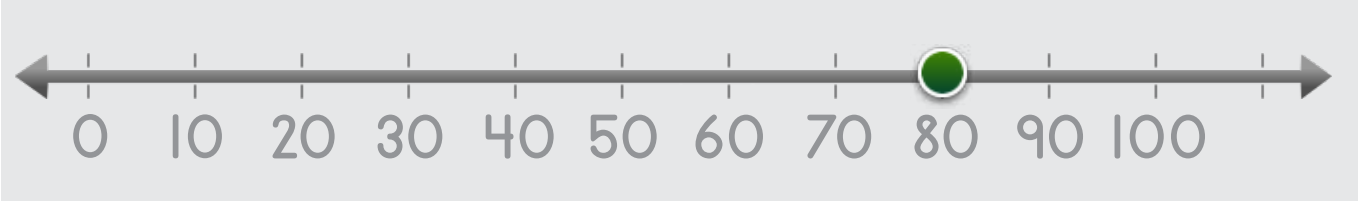

80 > ☐

Copyright © 2014 Symphony Learning LLC. Permission is granted to reproduce this sheet for classroom use.

Name: _____ Date: _____

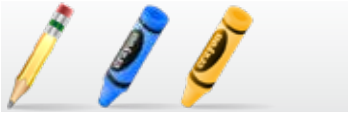

Manipulatives and Symbols

Draw bars and numbers to match.

1

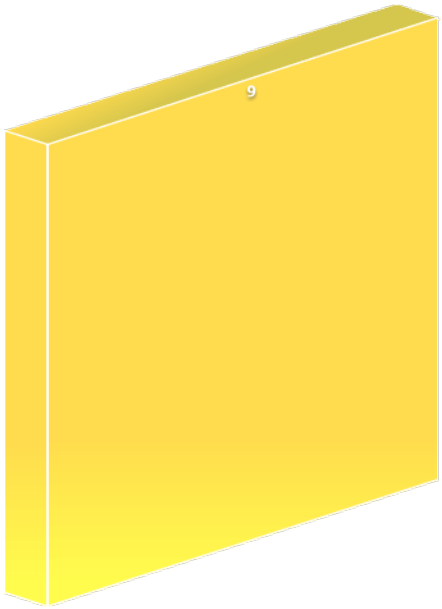

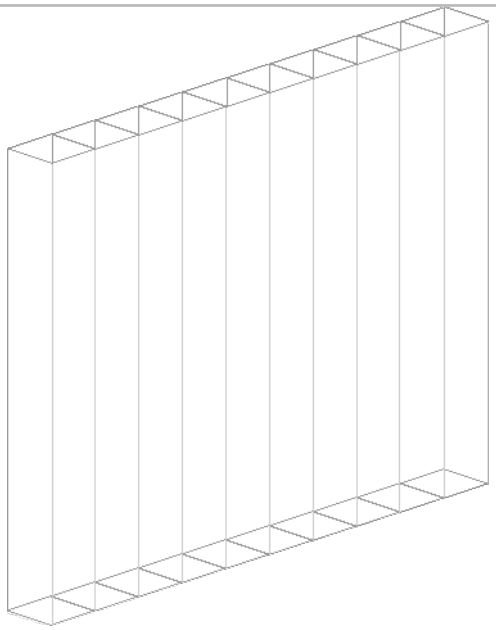

>

90 > ☐

2

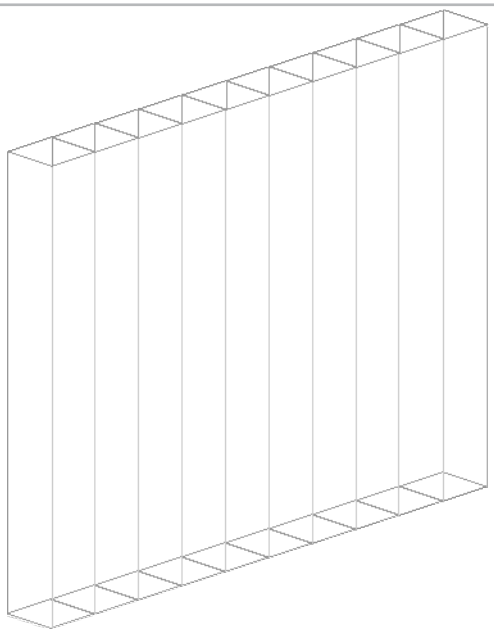

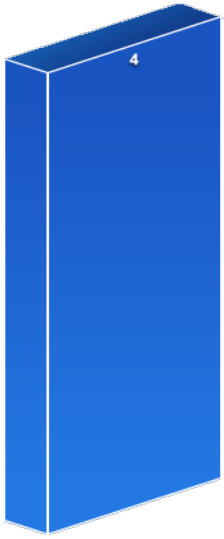

<

☐ < 40

Copyright © 2014 Symphony Learning LLC. Permission is granted to reproduce this sheet for classroom use.

Name: _____ Date: _____

Symbols

Fill in the boxes to make each number comparison true.

30 ☐ 10	90 > ☐
☐ > 60	70 ☐ 40
50 = ☐	☐ > 30
10 > ☐	☐ = 60
☐ > 70	40 ☐ 40
20 ☐ 20	80 > ☐
30 ☐ ☐	☐ ☐ 50

Copyright © 2014 Symphony Learning LLC. Permission is granted to reproduce this sheet for classroom use.

Name: _____ Date: _____

Symbols

Fill in the boxes to make each number comparison true.

80 ☐ 0	70 > ☐
☐ > 50	60 ☐ 40
40 = ☐	☐ > 30
20 > ☐	☐ = 70
☐ > 10	30 ☐ 30
70 ☐ 20	90 > ☐
40 ☐ ☐	☐ ☐ 60

Copyright © 2014 Symphony Learning LLC. Permission is granted to reproduce this sheet for classroom use.

Name: _____ Date: _____

Word Problems

Read the story.

During a trip, Dimitri traveled 50 miles the first day and 20 miles the second day. On which day did Dimitri travel the most?

Draw dot cards to make a model for the story.

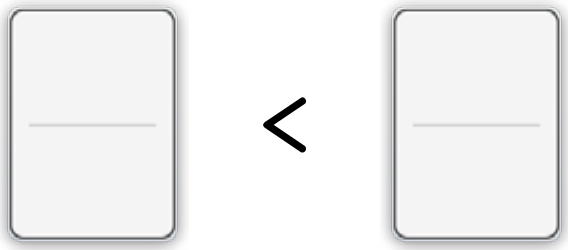

Write a number fact that matches your model.

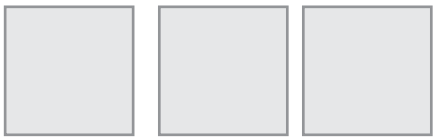

Answer: _____

Copyright © 2014 Symphony Learning LLC. Permission is granted to reproduce this sheet for classroom use.

Name: _____ Date: _____

Word Problems

Read the story.

Julia collected 60 seashells. Isaac collected 90 seashells. Who collected fewer seashells?

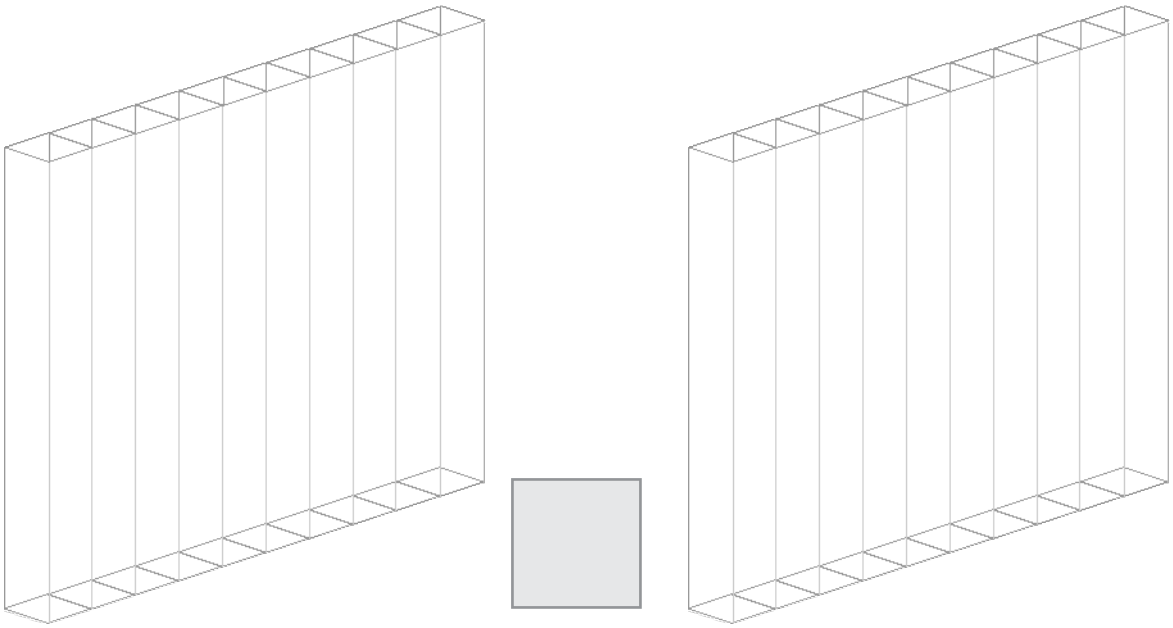

Draw bars to make a model for the story.

Write a number fact that matches your model.

Answer: _____

Copyright © 2014 Symphony Learning LLC. Permission is granted to reproduce this sheet for classroom use.