Name: _____ Date: _____

Checkpoint

Stage 13: Multiplication & Division

Dot Cards:

EQUAL GROUPS

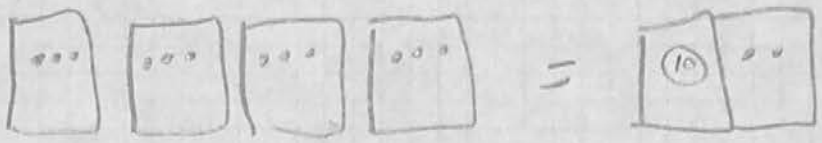

4 x 3 = 12

Grid:

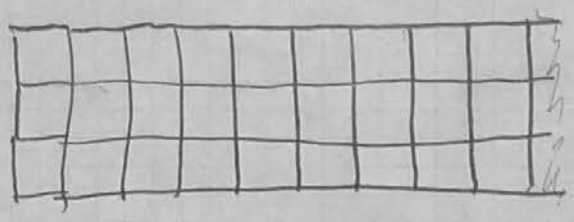

There are 3 rows.

Each row is 9 squares long.

There are 27 squares in all.

Copyright © 2019 Symphony Learning LLC. Permission is granted to reproduce this sheet for classroom use.

Name: _____ Date: _____

Checkpoint

Number Line:

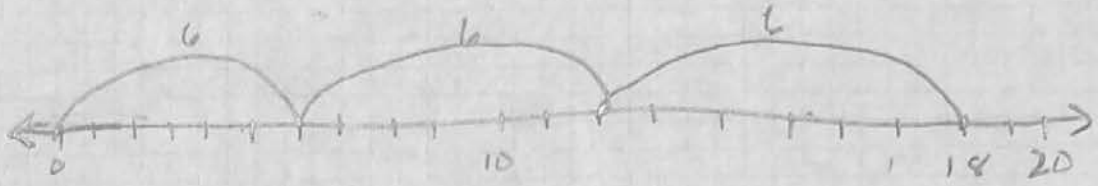

$18 \div 3 = 6$

or

$18 \div 6 = 3$

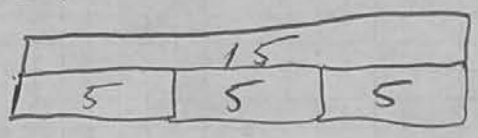

MY OWN:

Max eats 3 apples. If it takes him 5 minutes to eat each apple, how many minutes will it take to eat all the apples?

$3 \times 5 = 15$

15 minutes

Copyright © 2019 Symphony Learning LLC. Permission is granted to reproduce this sheet for classroom use.